Using Double Numberlines for Ratios

Name:

Use the double numberline to solve the problems.

1) The ratio of boys to girls at the park was 6 to 3. If there were 42 boys, how many girls were there?

boys

girls

2) A store had a sale where you could get 6 bags of cashews for $4. If you wanted to buy 60 bags, how much would it cost?

cashews

price

3) A movie theater put 2 cups of oil for every 3 batches of popcorn they made. After they had made 30 batches of popcorn, how much oil would they have used?

popcorn

oil

4) At a school fundraiser for every 5 boxes of chocolate sold you earn 2 points. If you were to sell 20 boxes, how many points would you have earned?

boxes

points

5) A builder could get 4 sheets of sheetrock for $10. If he bought 20 sheets, how much money would he have spent?

heetrock

price

6) For every 6 cans Tom collected for recycling he earned 9 cents. After he collected 30 cans, how much money would he have earned?

cans

money

7) In a video game for every 10 enemies defeat, you earned 8 points. If you defeated 50 enemies, how many points would you have earned?

enemies

points

8) On her MP3 player for every 9 pop song Carol had she also had 5 country song. If she has 18 pop songs on her MP3 player, how many country songs does she have?

pop

country

Answers

1. _____
2. _____
3. _____
4. _____
5. _____
6. _____
7. _____
8. _____

1-8	88	75	63	50	38	25	13	0

Using Double Numberlines for Ratios

Name: **Answer Key**

Use the double numberline to solve the problems.

1)

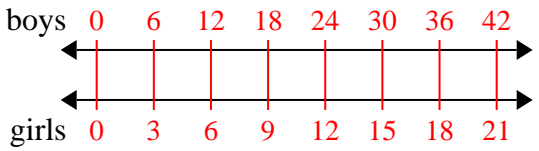

The ratio of boys to girls at the park was 6 to 3. If there were 42 boys, how many girls were there?

2)

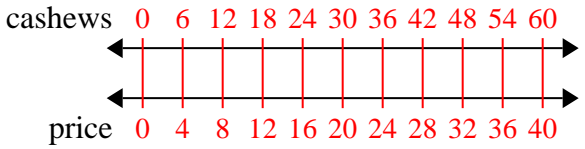

A store had a sale where you could get 6 bags of cashews for $4. If you wanted to buy 60 bags, how much would it cost?

3)

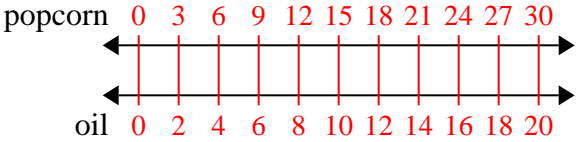

A movie theater put 2 cups of oil for every 3 batches of popcorn they made. After they had made 30 batches of popcorn, how much oil would they have used?

4)

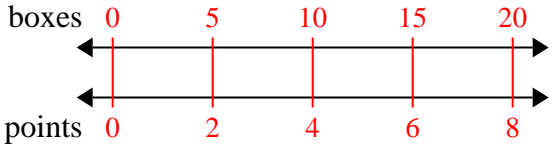

At a school fundraiser for every 5 boxes of chocolate sold you earn 2 points. If you were to sell 20 boxes, how many points would you have earned?

5)

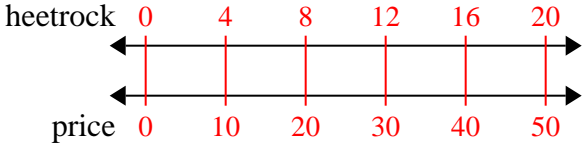

A builder could get 4 sheets of sheetrock for $10. If he bought 20 sheets, how much money would he have spent?

6)

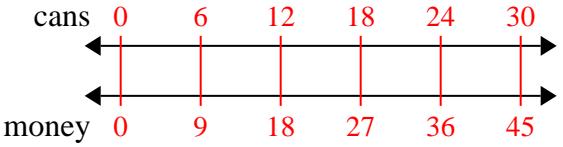

For every 6 cans Tom collected for recycling he earned 9 cents. After he collected 30 cans, how much money would he have earned?

7)

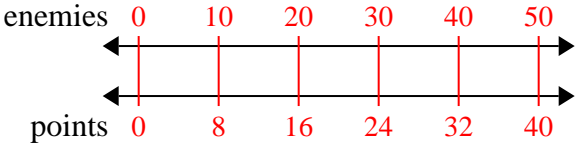

In a video game for every 10 enemies defeat, you earned 8 points. If you defeated 50 enemies, how many points would you have earned?

8)

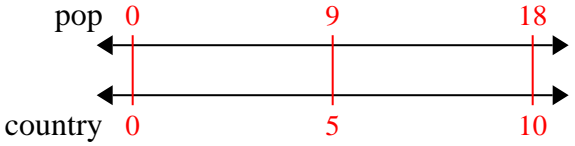

On her MP3 player for every 9 pop song Carol had she also had 5 country song. If she has 18 pop songs on her MP3 player, how many country songs does she have?

Answers

1. 21
2. 40
3. 20
4. 8
5. 50
6. 45
7. 40
8. 10

1-8	88	75	63	50	38	25	13	0