Reflecting on a Coordinate Plane

Name:

Reflect each shape as described.

1)

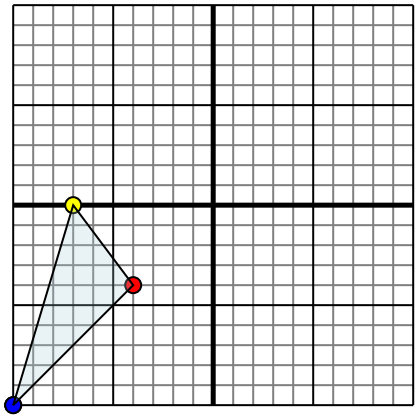

The shape above has the following coordinates:

A. (-4,-4)

B. (-7,0)

C. (-10,-10)

Reflect the shape over the X axis.

2)

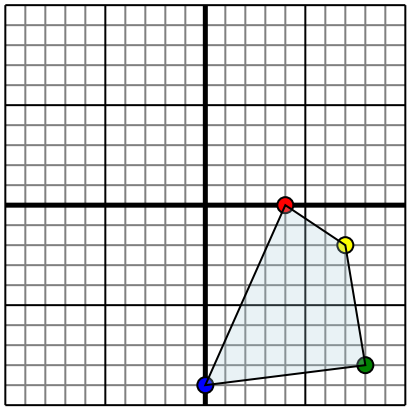

The shape above has the following coordinates:

A. (4,0)

B. (7,-2)

C. (8,-8)

D. (0,-9)

Reflect the shape over the X axis.

3)

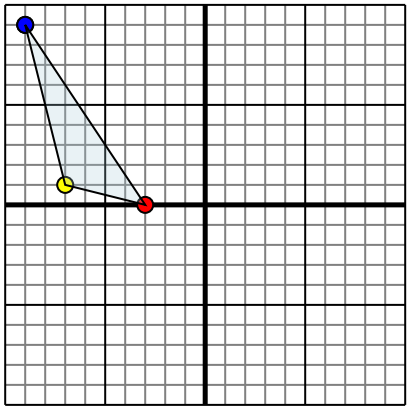

The shape above has the following coordinates:

A. (-3,0)

B. (-7,1)

C. (-9,9)

Reflect the shape over the X axis.

4)

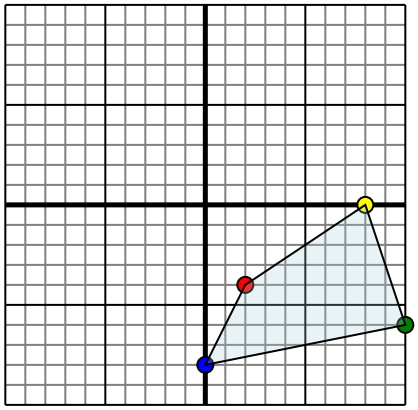

The shape above has the following coordinates:

A. (2,-4)

B. (8,0)

C. (10,-6)

D. (0,-8)

Reflect the shape over the Y axis.

Answers

1. ___ ___ ___ ___

2. ___ ___ ___ ___ ___

3. ___ ___ ___ ___

4. ___ ___ ___ ___ ___

Reflecting on a Coordinate Plane

Name: **Answer Key**

Reflect each shape as described.

1)

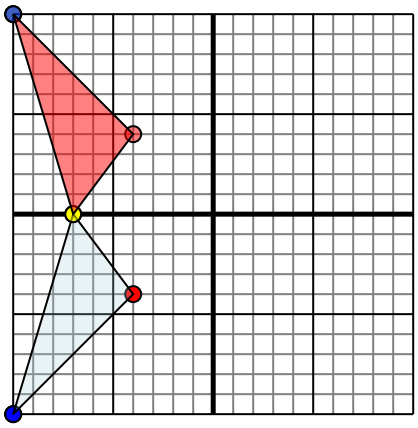

The shape above has the following coordinates:

A. (-4,-4)

B. (-7,0)

C. (-10,-10)

Reflect the shape over the X axis.

2)

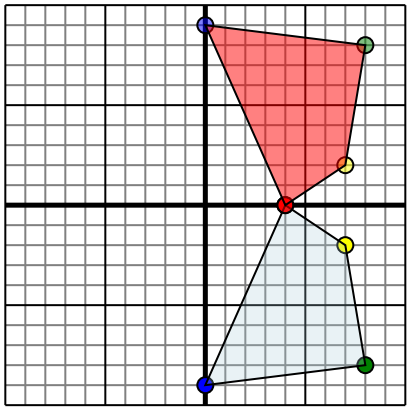

The shape above has the following coordinates:

A. (4,0)

B. (7,-2)

C. (8,-8)

D. (0,-9)

Reflect the shape over the X axis.

3)

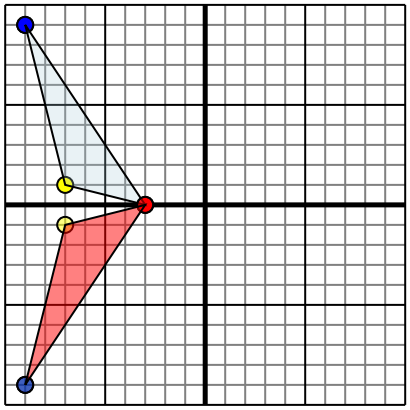

The shape above has the following coordinates:

A. (-3,0)

B. (-7,1)

C. (-9,9)

Reflect the shape over the X axis.

4)

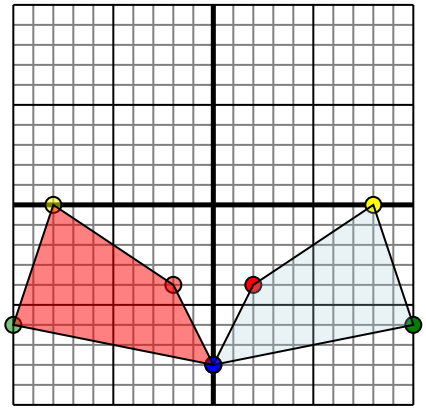

The shape above has the following coordinates:

A. (2,-4)

B. (8,0)

C. (10,-6)

D. (0,-8)

Reflect the shape over the Y axis.

Answers

1. -4,4 -7,0 -10,10 Graph
2. 4,0 7,2 8,8 0,9 Graph
3. -3,0 -7,-1 -9,-9 Graph
4. -2,-4 -8,0 -10,-6 0,-8 Graph