Reading a Bar Graph

Name:

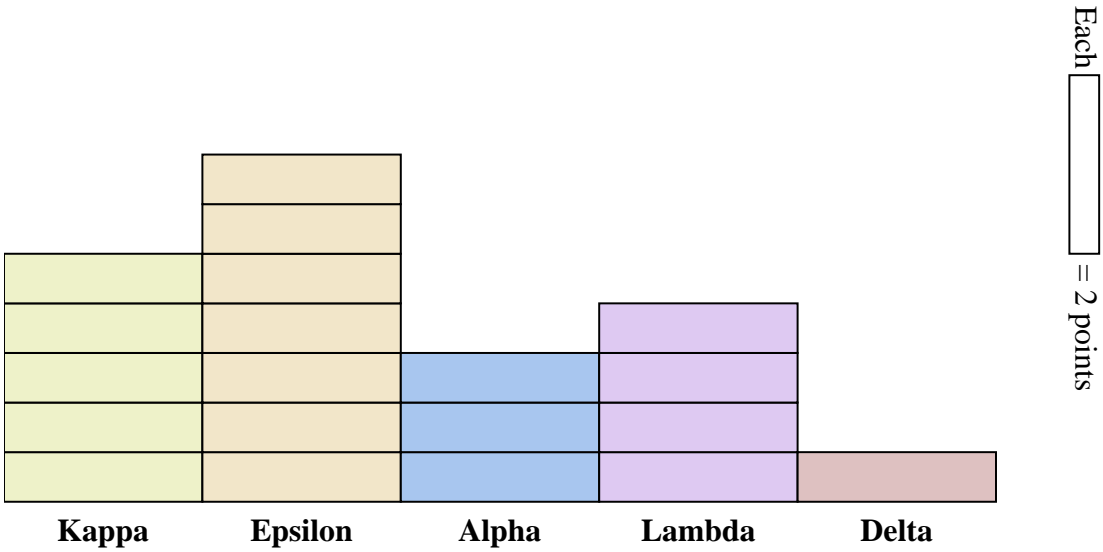

Solve each problem.

1) How many more points did team Epsilon score than team Delta?

2) Which team scored the most points?

3) Which team scored the fewest points?

4) What is the total number of points earned in the game?

5) Did team Delta or team Kappa score fewer points?

6) Did team Lambda or team Epsilon score more points?

7) Which team scored 8 points?

8) How many points did team Kappa score?

9) What is the combined points scored by Kappa and Alpha?

10) What is the difference in the number of points Kappa scored and the number Epsilon scored?

Answers

1. _____
2. _____
3. _____
4. _____
5. _____
6. _____
7. _____
8. _____
9. _____
10. _____

1-10	90	80	70	60	50	40	30	20	10	0

Reading a Bar Graph

Name: **Answer Key**

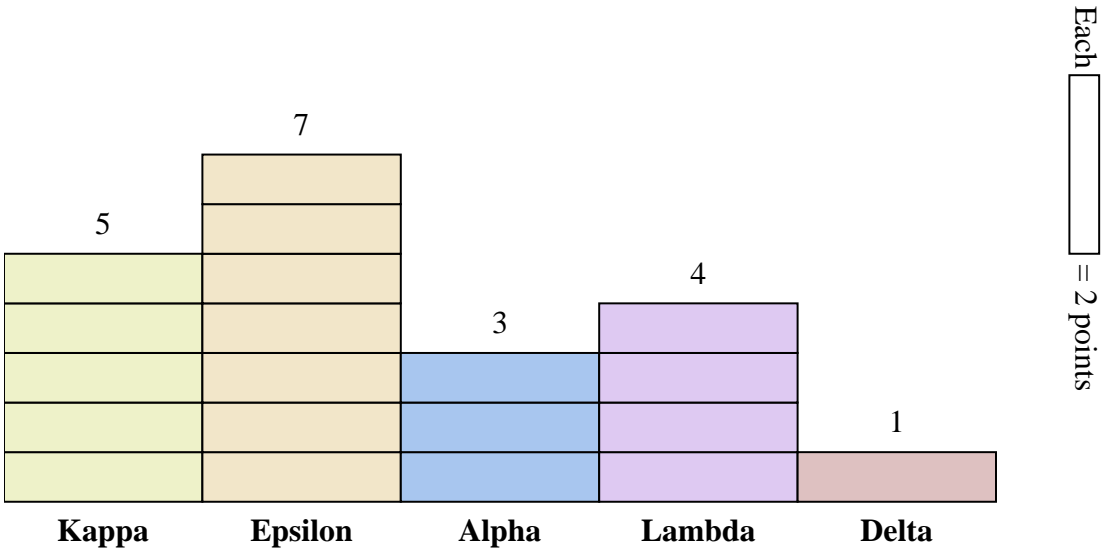

Solve each problem.

1) How many more points did team Epsilon score than team Delta?

2) Which team scored the most points?

3) Which team scored the fewest points?

4) What is the total number of points earned in the game?

5) Did team Delta or team Kappa score fewer points?

6) Did team Lambda or team Epsilon score more points?

7) Which team scored 8 points?

8) How many points did team Kappa score?

9) What is the combined points scored by Kappa and Alpha?

10) What is the difference in the number of points Kappa scored and the number Epsilon scored?

Answers

1. **12**
2. **Epsilon**
3. **Delta**
4. **40**
5. **Delta**
6. **Epsilon**
7. **Lambda**
8. **10**
9. **16**
10. **4**