# Reading a Venn Diagram

Name:

**Use the diagram to solve each problem.**

**1)**

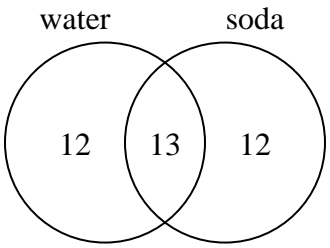

The diagram below shows the drinks people consumed at the football game.

How many people drank water?

**2)**

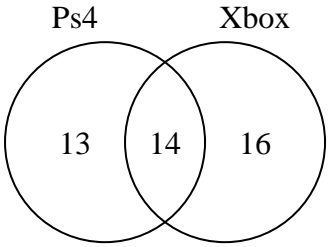

The diagram below shows the game consoles students owned.

How many people did not own both a Ps4 and a Xbox?

**3)**

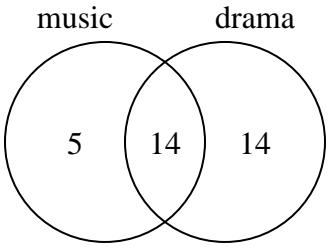

The diagram below shows the classes students are taking.

How many students are taking both music and drama?

**4)**

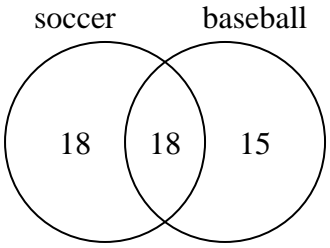

The diagram below shows the sports people watched.

How many people only watched soccer?

**5)**

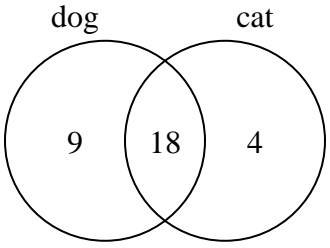

The diagram below shows the pets students in a class owned.

How many people had a dog?

**6)**

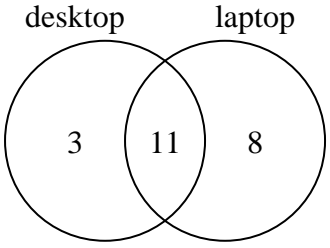

The diagram below shows the types of computers students owned.

How many students did not own both a desktop and a laptop computer?

**Answers**

1. _____
2. _____
3. _____
4. _____
5. _____
6. _____

# Reading a Venn Diagram

Name: **Answer Key**

**Use the diagram to solve each problem.**

**1)**

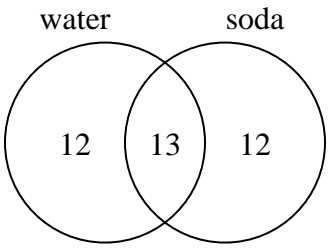

The diagram below shows the drinks people consumed at the football game.

How many people drank water?

**2)**

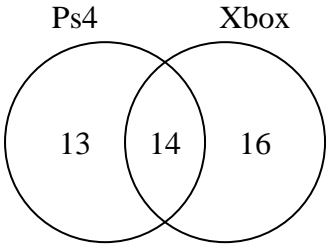

The diagram below shows the game consoles students owned.

How many people did not own both a Ps4 and a Xbox?

**3)**

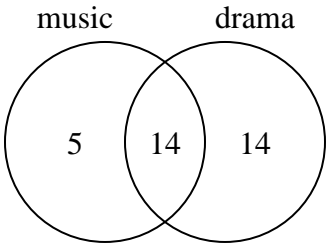

The diagram below shows the classes students are taking.

How many students are taking both music and drama?

**4)**

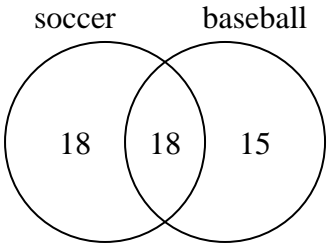

The diagram below shows the sports people watched.

How many people only watched soccer?

**5)**

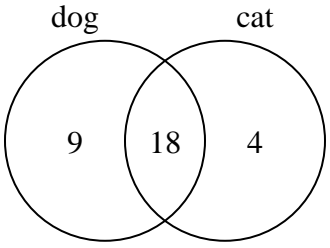

The diagram below shows the pets students in a class owned.

How many people had a dog?

**6)**

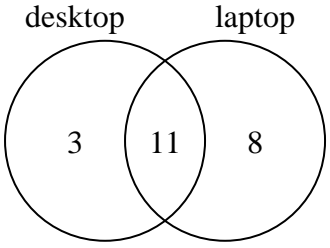

The diagram below shows the types of computers students owned.

How many students did not own both a desktop and a laptop computer?

**Answers**

1. 25
2. 29
3. 14
4. 18
5. 27
6. 11