Filling in Venn Diagrams from a Table

Name:

Solve each problem.

1)

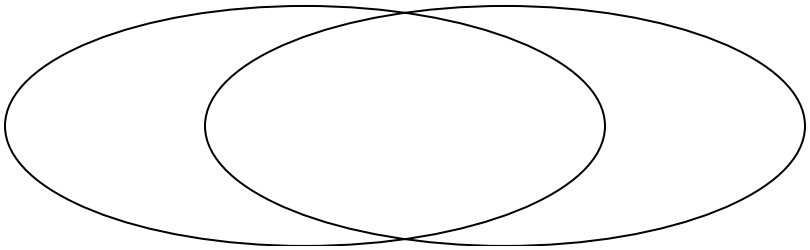

The table below shows the physical traits of several pets in a pet shelter. Use the chart to fill in the Venn Diagram.

	Sparkles	Coco	Alfus	Bubbles	Lucky	Emily
Breed	Pure	Mixed	Pure	Pure	Pure	Mixed
Fur Length	Long	Short	Short	Short	Long	Short

Pure Breed **Short Hair**

2)

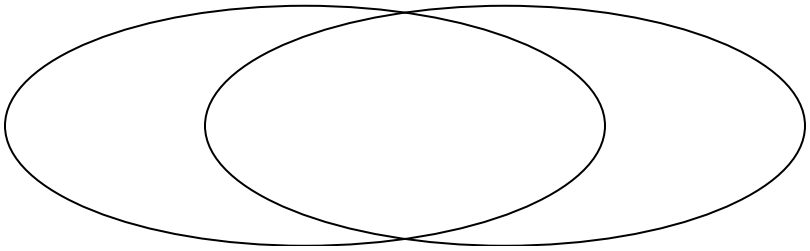

The table below shows the attributes of several types of candy. Use the chart to fill in the Venn Diagram.

	Yum-Yums	Googlies	Banonza	Dubbles	Ribbles	Fidgies
Type	Soft	Hard	Soft	Hard	Soft	Hard
Package	Box	Bag	Box	Box	Box	Bag

Hard Candy **Box Package**

3)

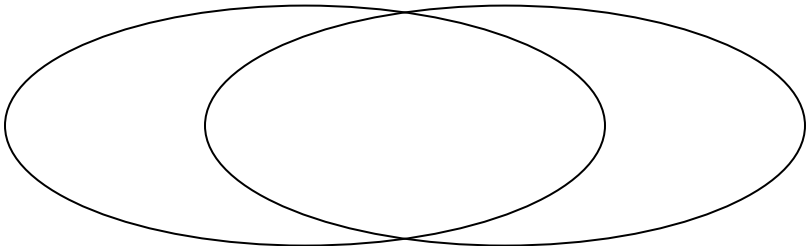

The table below shows the physical traits of different students. Use the chart to fill in the Venn Diagram.

	Rey	Vicky	Gary	Faye	Sam	Jane
Dominant Hand	Right	Left	Left	Left	Left	Right
Hair Color	Blonde	Red	Blonde	Blonde	Red	Blonde

Left Handed **Blonde Hair**

Solve each problem.

1)

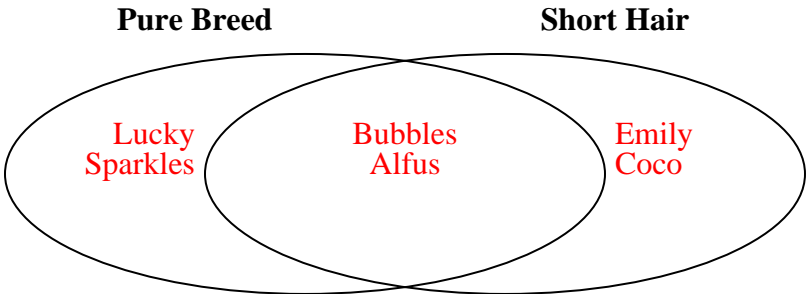

The table below shows the physical traits of several pets in a pet shelter. Use the chart to fill in the Venn Diagram.

	Sparkles	Coco	Alfus	Bubbles	Lucky	Emily
Breed	Pure	Mixed	Pure	Pure	Pure	Mixed
Fur Length	Long	Short	Short	Short	Long	Short

2)

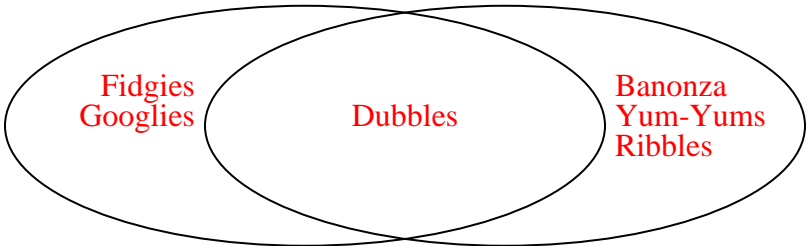

The table below shows the attributes of several types of candy. Use the chart to fill in the Venn Diagram.

	Yum-Yums	Googlies	Banonza	Dubbles	Ribbles	Fidgies
Type	Soft	Hard	Soft	Hard	Soft	Hard
Package	Box	Bag	Box	Box	Box	Bag

3)

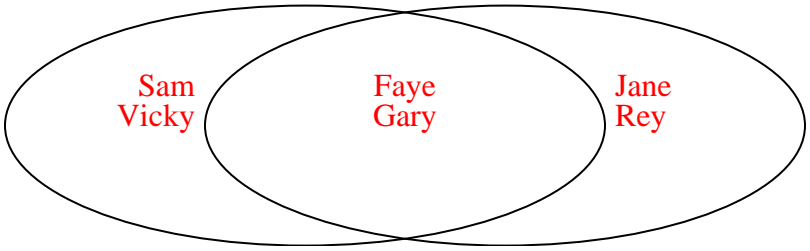

The table below shows the physical traits of different students. Use the chart to fill in the Venn Diagram.

	Rey	Vicky	Gary	Faye	Sam	Jane
Dominant Hand	Right	Left	Left	Left	Left	Right
Hair Color	Blonde	Red	Blonde	Blonde	Red	Blonde