Creating Clocks Name:

Draw the hour and minute hand on the clock so it represents the time shown.

1) 3:02

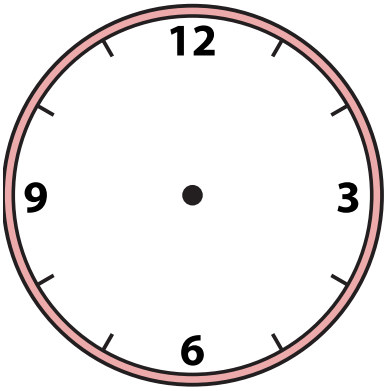

2)

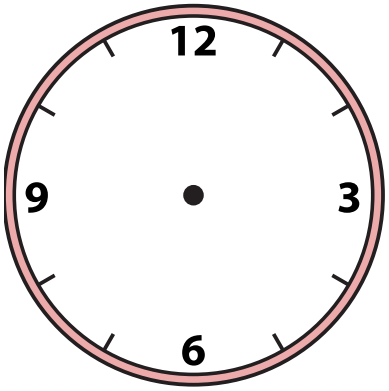

10:17

3) 7:47

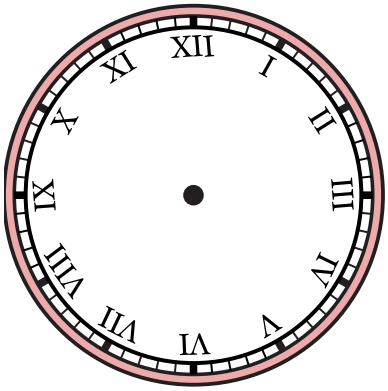

4) 5:14

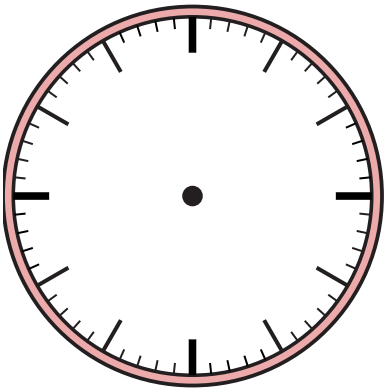

5)

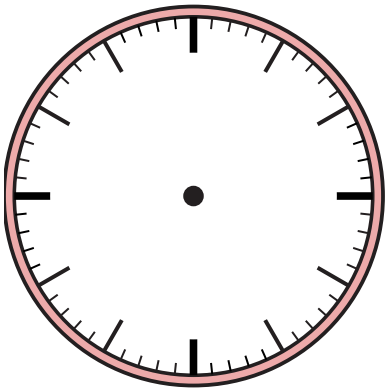

12:17

6)

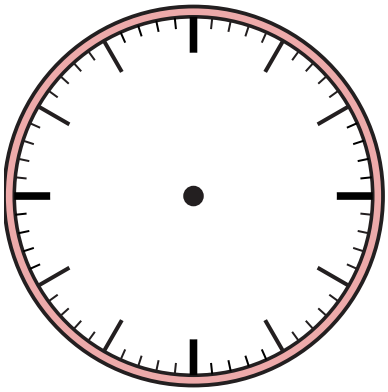

12:15

7) 6:14

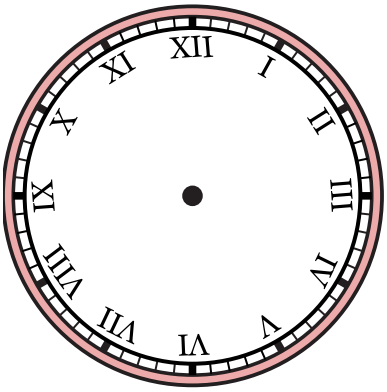

8)

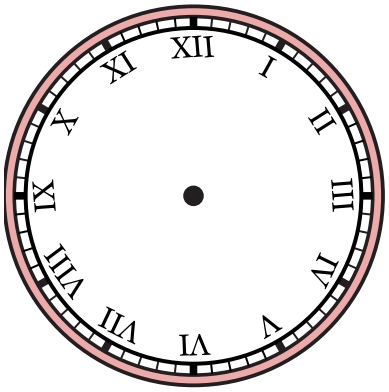

12:52

9)

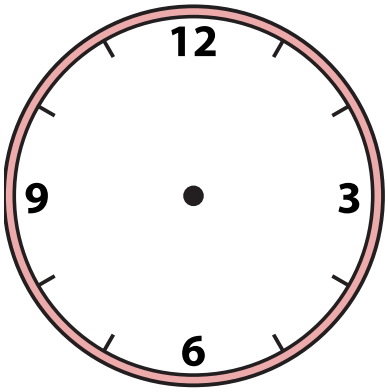

12:18

Creating Clocks Name: **Answer Key**

Draw the hour and minute hand on the clock so it represents the time shown.

1) 3:02

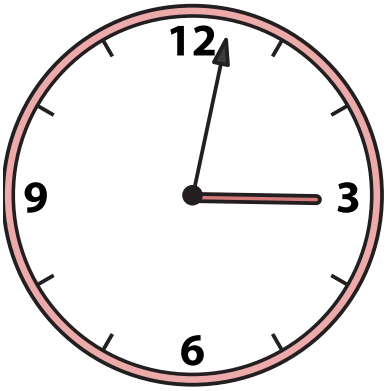

2)

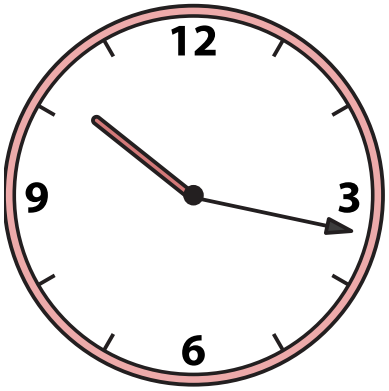

10:17

3) 7:47

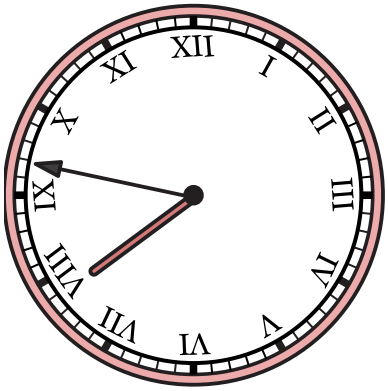

4) 5:14

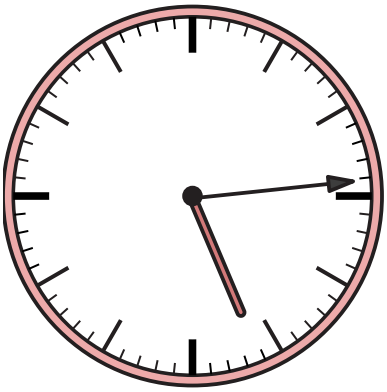

5)

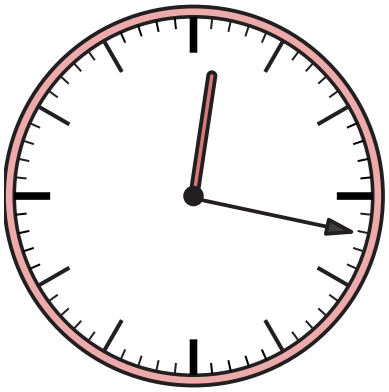

12:17

6)

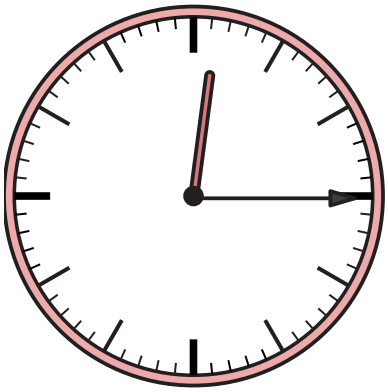

12:15

7) 6:14

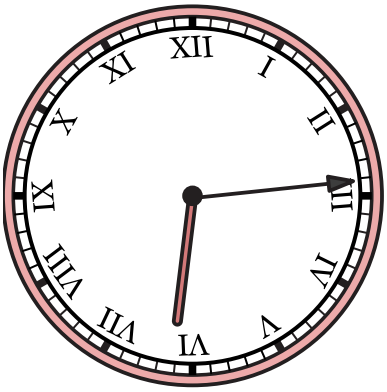

8)

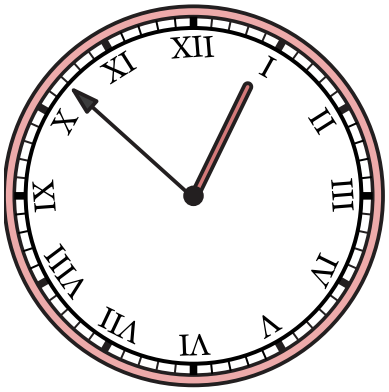

12:52

9)

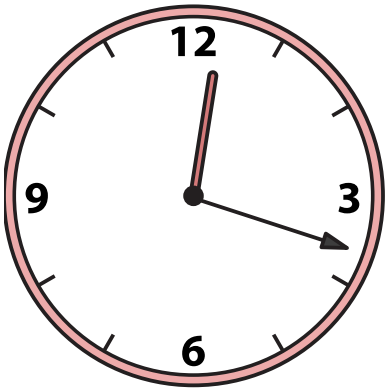

12:18