Creating Clocks Name:

Draw the hour and minute hand on the clock so it represents the time shown.

1)

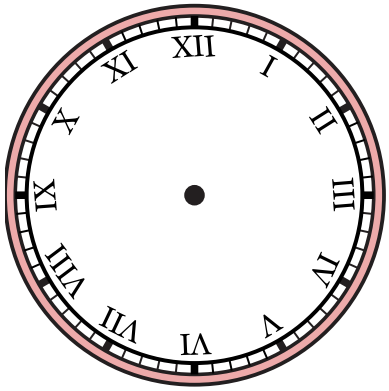

12:14

2) 9:35

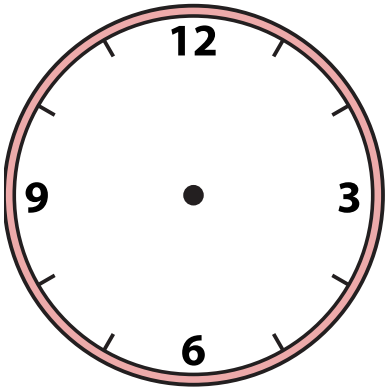

3) 8:53

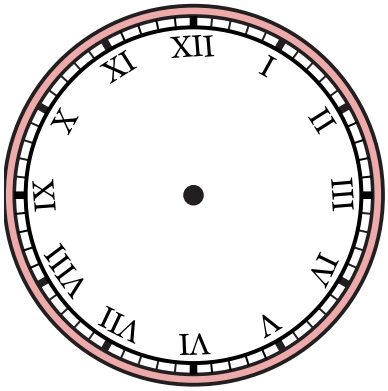

4) 2:53

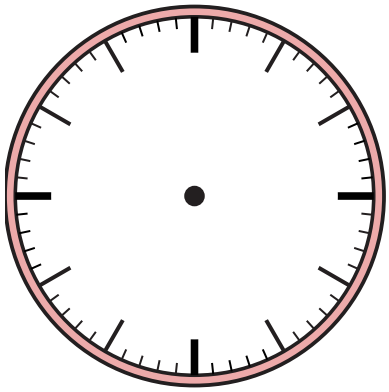

5)

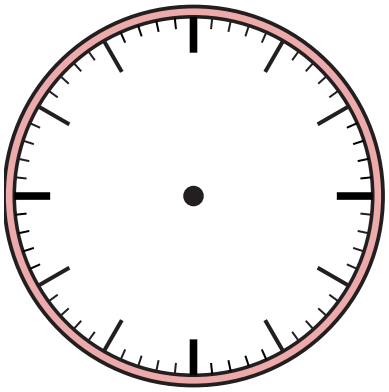

10:59

6) 4:43

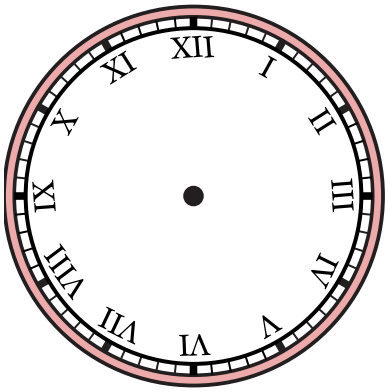

7) 5:53

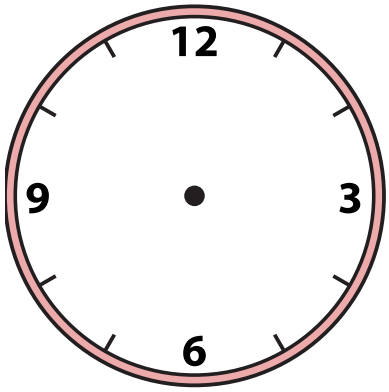

8)

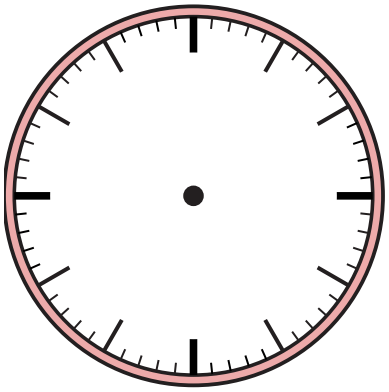

11:39

9) 9:46

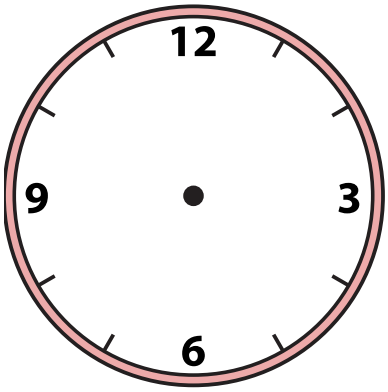

Draw the hour and minute hand on the clock so it represents the time shown.

1)

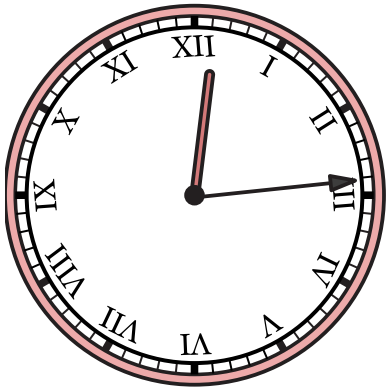

12:14

2) 9:35

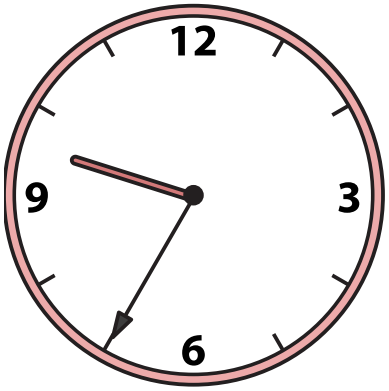

3) 8:53

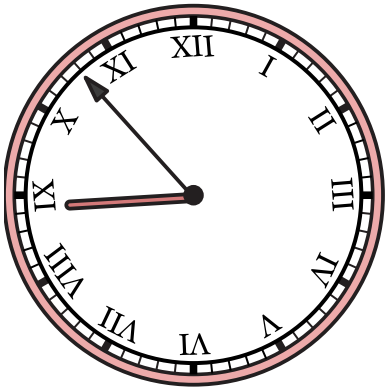

4) 2:53

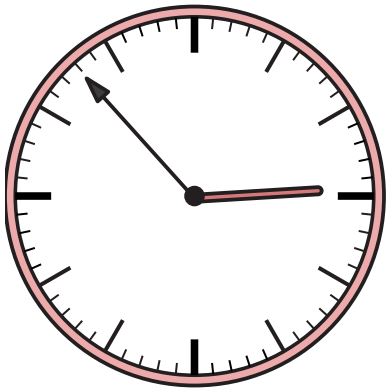

5)

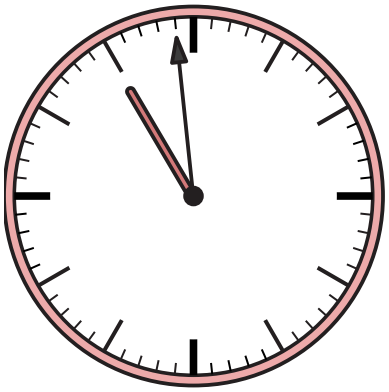

10:59

6) 4:43

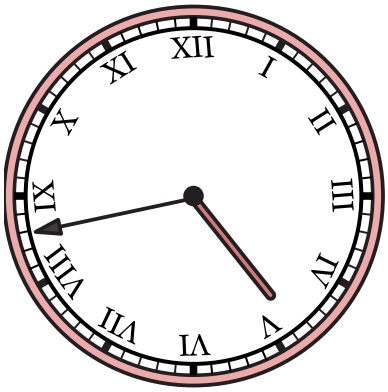

7) 5:53

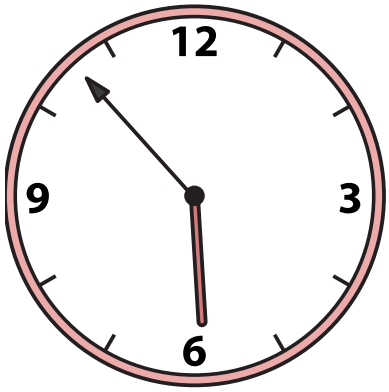

8)

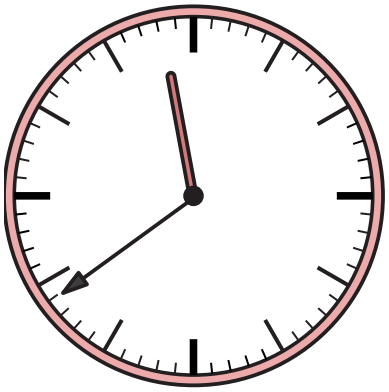

11:39

9) 9:46

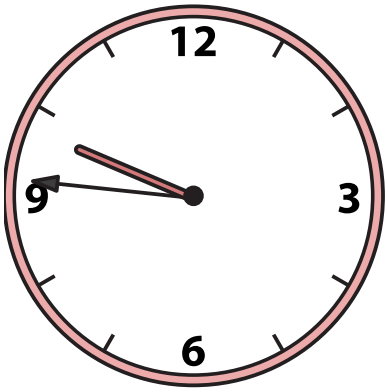

1-9	89	78	67	56	44	33	22	11	0