Reading a Pie Graph

Name:

Use the graph to solve.

Favorite Game Character

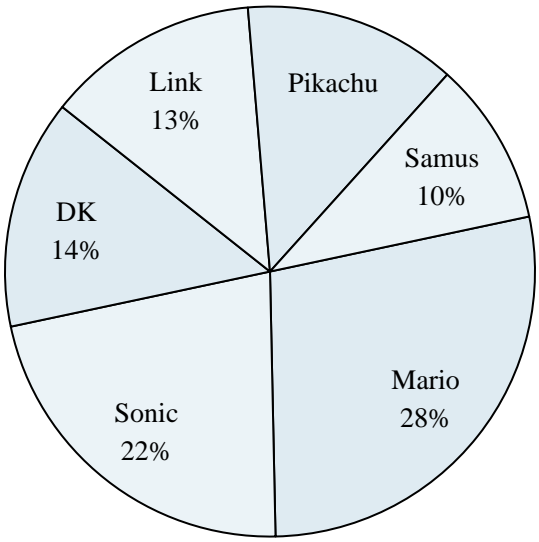

1) What percent of people said Link was their favorite?

2) Which character was the most popular?

3) Which two characters did about half the people say was their favorite?

4) What percent of people said either Pikachu or Samus was their favorite?

5) Which character was the least popular?

Favorite Pet

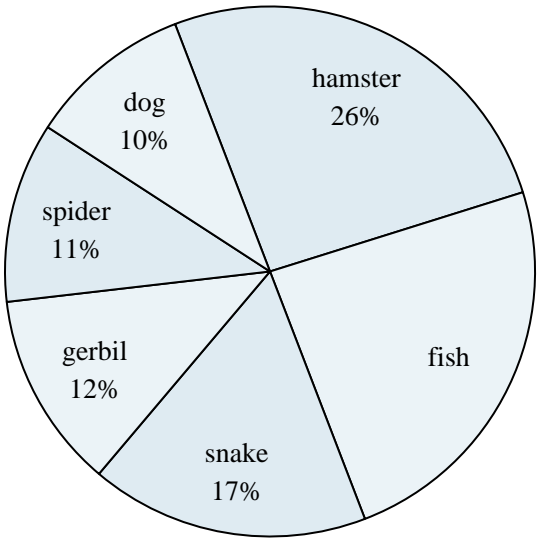

6) Which two pets did about half the people say was their favorite?

7) What percent of people said the fish was their favorite pet?

8) Which pet did the least amount of people say was their favorite?

9) What percent of people preferred either the hamster or the gerbil?

10) Which pet did the greatest number of people like?

Answers

1. _____
2. _____
3. _____
4. _____
5. _____
6. _____
7. _____
8. _____
9. _____
10. _____

1-10	90	80	70	60	50	40	30	20	10	0

Reading a Pie Graph

Name: **Answer Key**

Use the graph to solve.

Favorite Game Character

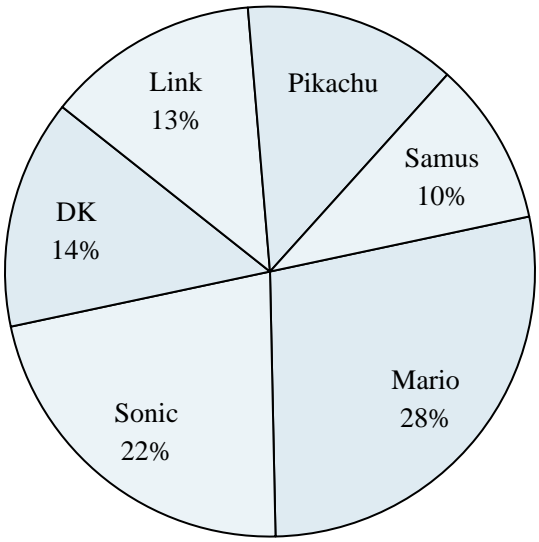

1) What percent of people said Link was their favorite?

2) Which character was the most popular?

3) Which two characters did about half the people say was their favorite?

4) What percent of people said either Pikachu or Samus was their favorite?

5) Which character was the least popular?

Favorite Pet

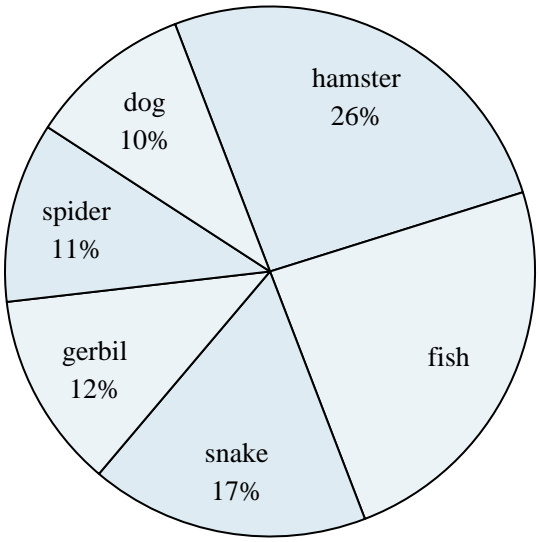

6) Which two pets did about half the people say was their favorite?

7) What percent of people said the fish was their favorite pet?

8) Which pet did the least amount of people say was their favorite?

9) What percent of people preferred either the hamster or the gerbil?

10) Which pet did the greatest number of people like?

Answers

1. **13%**
2. **Mario**
3. **Mario & Sonic**
4. **23%**
5. **Samus**
6. **hamster & fish**
7. **24%**
8. **dog**
9. **38%**
10. **hamster**

1-10	90	80	70	60	50	40	30	20	10	0