Determine which choice best continues the pattern.

1) Determine which numbers best complete the pattern below.

2	12	22	32	42	?	?

A. 51 , 64
B. 32 , 22
C. 62 , 72
D. 52 , 62

2) Determine which numbers best complete the pattern below.

36	45	54	63	72	?	?

A. 81 , 90
B. 90 , 99
C. 79 , 92
D. 63 , 54

3) Determine which numbers best complete the pattern below.

10	12	14	16	18	?	?

A. 20 , 22
B. 21 , 24
C. 16 , 14
D. 22 , 24

4) Determine which numbers best complete the pattern below.

39	47	55	63	71	?	?

A. 87 , 95
B. 63 , 55
C. 79 , 87
D. 81 , 85

5) Determine which numbers best complete the pattern below.

88	80	72	64	56	?	?

A. 40 , 32
B. 48 , 56
C. 48 , 40
D. 46 , 38

6) Determine which numbers best complete the pattern below.

51	45	39	33	27	?	?

A. 21 , 15
B. 21 , 27
C. 22 , 17
D. 15 , 9

7) Determine which numbers best complete the pattern below.

55	49	43	37	31	?	?

A. 19 , 13
B. 25 , 31
C. 25 , 19
D. 26 , 18

8) Determine which numbers best complete the pattern below.

41	43	45	47	49	?	?

A. 47 , 45
B. 51 , 53
C. 53 , 55
D. 49 , 52

9) Determine which numbers best complete the pattern below.

26	34	42	50	58	?	?

A. 66 , 74
B. 74 , 82
C. 50 , 42
D. 64 , 75

10) Determine which numbers best complete the pattern below.

35	32	29	26	23	?	?

A. 20 , 23
B. 17 , 14
C. 20 , 17
D. 21 , 19

Answers

1. _____
2. _____
3. _____
4. _____
5. _____
6. _____
7. _____
8. _____
9. _____
10. _____

1-10	90	80	70	60	50	40	30	20	10	0

Continuing Patterns

Name: **Answer Key**

Determine which choice best continues the pattern.

1) Determine which numbers best complete the pattern below.

2	12	22	32	42	?	?

A. 51 , 64
B. 32 , 22
C. 62 , 72
D. 52 , 62

2) Determine which numbers best complete the pattern below.

36	45	54	63	72	?	?

A. 81 , 90
B. 90 , 99
C. 79 , 92
D. 63 , 54

3) Determine which numbers best complete the pattern below.

10	12	14	16	18	?	?

A. 20 , 22
B. 21 , 24
C. 16 , 14
D. 22 , 24

4) Determine which numbers best complete the pattern below.

39	47	55	63	71	?	?

A. 87 , 95
B. 63 , 55
C. 79 , 87
D. 81 , 85

5) Determine which numbers best complete the pattern below.

88	80	72	64	56	?	?

A. 40 , 32
B. 48 , 56
C. 48 , 40
D. 46 , 38

6) Determine which numbers best complete the pattern below.

51	45	39	33	27	?	?

A. 21 , 15
B. 21 , 27
C. 22 , 17
D. 15 , 9

7) Determine which numbers best complete the pattern below.

55	49	43	37	31	?	?

A. 19 , 13
B. 25 , 31
C. 25 , 19
D. 26 , 18

8) Determine which numbers best complete the pattern below.

41	43	45	47	49	?	?

A. 47 , 45
B. 51 , 53
C. 53 , 55
D. 49 , 52

9) Determine which numbers best complete the pattern below.

26	34	42	50	58	?	?

A. 66 , 74
B. 74 , 82
C. 50 , 42
D. 64 , 75

10) Determine which numbers best complete the pattern below.

35	32	29	26	23	?	?

A. 20 , 23
B. 17 , 14
C. 20 , 17
D. 21 , 19

Answers

1. D
2. A
3. A
4. C
5. C
6. A
7. C
8. B
9. A
10. C

1-10	90	80	70	60	50	40	30	20	10	0

Determine which choice best continues the pattern.

1) Determine which numbers best complete the pattern below.

32	34	36	38	40	?	?

A. 40 , 46
B. 38 , 36
C. 44 , 46
D. 42 , 44

2) Determine which numbers best complete the pattern below.

19	27	35	43	51	?	?

A. 60 , 66
B. 43 , 35
C. 59 , 67
D. 67 , 75

3) Determine which numbers best complete the pattern below.

103	95	87	79	71	?	?

A. 63 , 55
B. 63 , 71
C. 55 , 47
D. 64 , 57

4) Determine which numbers best complete the pattern below.

54	50	46	42	38	?	?

A. 33 , 31
B. 34 , 30
C. 30 , 26
D. 34 , 38

5) Determine which numbers best complete the pattern below.

61	55	49	43	37	?	?

A. 29 , 27
B. 31 , 37
C. 25 , 19
D. 31 , 25

6) Determine which numbers best complete the pattern below.

87	81	75	69	63	?	?

A. 57 , 51
B. 56 , 53
C. 51 , 45
D. 57 , 63

7) Determine which numbers best complete the pattern below.

48	54	60	66	72	?	?

A. 78 , 84
B. 76 , 85
C. 84 , 90
D. 66 , 60

8) Determine which numbers best complete the pattern below.

2	12	22	32	42	?	?

A. 54 , 60
B. 52 , 62
C. 62 , 72
D. 32 , 22

9) Determine which numbers best complete the pattern below.

46	41	36	31	26	?	?

A. 21 , 26
B. 21 , 16
C. 16 , 11
D. 19 , 15

10) Determine which numbers best complete the pattern below.

69	65	61	57	53	?	?

A. 49 , 53
B. 47 , 43
C. 45 , 41
D. 49 , 45

Answers

1. _____
2. _____
3. _____
4. _____
5. _____
6. _____
7. _____
8. _____
9. _____
10. _____

1-10	90	80	70	60	50	40	30	20	10	0

Determine which choice best continues the pattern.

1) Determine which numbers best complete the pattern below.

32	34	36	38	40	?	?

A. 40 , 46
B. 38 , 36
C. 44 , 46
D. 42 , 44

2) Determine which numbers best complete the pattern below.

19	27	35	43	51	?	?

A. 60 , 66
B. 43 , 35
C. 59 , 67
D. 67 , 75

3) Determine which numbers best complete the pattern below.

103	95	87	79	71	?	?

A. 63 , 55
B. 63 , 71
C. 55 , 47
D. 64 , 57

4) Determine which numbers best complete the pattern below.

54	50	46	42	38	?	?

A. 33 , 31
B. 34 , 30
C. 30 , 26
D. 34 , 38

5) Determine which numbers best complete the pattern below.

61	55	49	43	37	?	?

A. 29 , 27
B. 31 , 37
C. 25 , 19
D. 31 , 25

6) Determine which numbers best complete the pattern below.

87	81	75	69	63	?	?

A. 57 , 51
B. 56 , 53
C. 51 , 45
D. 57 , 63

7) Determine which numbers best complete the pattern below.

48	54	60	66	72	?	?

A. 78 , 84
B. 76 , 85
C. 84 , 90
D. 66 , 60

8) Determine which numbers best complete the pattern below.

2	12	22	32	42	?	?

A. 54 , 60
B. 52 , 62
C. 62 , 72
D. 32 , 22

9) Determine which numbers best complete the pattern below.

46	41	36	31	26	?	?

A. 21 , 26
B. 21 , 16
C. 16 , 11
D. 19 , 15

10) Determine which numbers best complete the pattern below.

69	65	61	57	53	?	?

A. 49 , 53
B. 47 , 43
C. 45 , 41
D. 49 , 45

Answers

1. D
2. C
3. A
4. B
5. D
6. A
7. A
8. B
9. B
10. D

1-10	90	80	70	60	50	40	30	20	10	0

Determine which choice best continues the pattern.

1) Determine which numbers best complete the pattern below.

37	44	51	58	65	?	?

A. 79 , 86
B. 71 , 81
C. 58 , 51
D. 72 , 79

2) Determine which numbers best complete the pattern below.

53	47	41	35	29	?	?

A. 23 , 29
B. 17 , 11
C. 23 , 17
D. 24 , 18

3) Determine which numbers best complete the pattern below.

84	78	72	66	60	?	?

A. 55 , 47
B. 54 , 60
C. 54 , 48
D. 48 , 42

4) Determine which numbers best complete the pattern below.

78	68	58	48	38	?	?

A. 28 , 38
B. 28 , 18
C. 18 , 8
D. 29 , 17

5) Determine which numbers best complete the pattern below.

23	29	35	41	47	?	?

A. 41 , 35
B. 59 , 65
C. 53 , 59
D. 51 , 58

6) Determine which numbers best complete the pattern below.

101	93	85	77	69	?	?

A. 53 , 45
B. 59 , 52
C. 61 , 53
D. 61 , 69

7) Determine which numbers best complete the pattern below.

33	37	41	45	49	?	?

A. 45 , 41
B. 52 , 55
C. 57 , 61
D. 53 , 57

8) Determine which numbers best complete the pattern below.

67	61	55	49	43	?	?

A. 31 , 25
B. 39 , 30
C. 37 , 43
D. 37 , 31

9) Determine which numbers best complete the pattern below.

99	90	81	72	63	?	?

A. 54 , 45
B. 54 , 63
C. 53 , 44
D. 45 , 36

10) Determine which numbers best complete the pattern below.

72	66	60	54	48	?	?

A. 42 , 48
B. 40 , 34
C. 36 , 30
D. 42 , 36

Answers

1. _____
2. _____
3. _____
4. _____
5. _____
6. _____
7. _____
8. _____
9. _____
10. _____

1-10	90	80	70	60	50	40	30	20	10	0

Continuing Patterns

Name: **Answer Key**

Determine which choice best continues the pattern.

1) Determine which numbers best complete the pattern below.

37	44	51	58	65	?	?

A. 79 , 86
B. 71 , 81
C. 58 , 51
D. 72 , 79

2) Determine which numbers best complete the pattern below.

53	47	41	35	29	?	?

A. 23 , 29
B. 17 , 11
C. 23 , 17
D. 24 , 18

3) Determine which numbers best complete the pattern below.

84	78	72	66	60	?	?

A. 55 , 47
B. 54 , 60
C. 54 , 48
D. 48 , 42

4) Determine which numbers best complete the pattern below.

78	68	58	48	38	?	?

A. 28 , 38
B. 28 , 18
C. 18 , 8
D. 29 , 17

5) Determine which numbers best complete the pattern below.

23	29	35	41	47	?	?

A. 41 , 35
B. 59 , 65
C. 53 , 59
D. 51 , 58

6) Determine which numbers best complete the pattern below.

101	93	85	77	69	?	?

A. 53 , 45
B. 59 , 52
C. 61 , 53
D. 61 , 69

7) Determine which numbers best complete the pattern below.

33	37	41	45	49	?	?

A. 45 , 41
B. 52 , 55
C. 57 , 61
D. 53 , 57

8) Determine which numbers best complete the pattern below.

67	61	55	49	43	?	?

A. 31 , 25
B. 39 , 30
C. 37 , 43
D. 37 , 31

9) Determine which numbers best complete the pattern below.

99	90	81	72	63	?	?

A. 54 , 45
B. 54 , 63
C. 53 , 44
D. 45 , 36

10) Determine which numbers best complete the pattern below.

72	66	60	54	48	?	?

A. 42 , 48
B. 40 , 34
C. 36 , 30
D. 42 , 36

Answers

1. D
2. C
3. C
4. B
5. C
6. C
7. D
8. D
9. A
10. D

1-10	90	80	70	60	50	40	30	20	10	0

Determine which choice best continues the pattern.

1) Determine which numbers best complete the pattern below.

48	52	56	60	64	?	?

A. 60 , 56
B. 72 , 76
C. 68 , 72
D. 67 , 74

2) Determine which numbers best complete the pattern below.

64	58	52	46	40	?	?

A. 34 , 40
B. 36 , 26
C. 28 , 22
D. 34 , 28

3) Determine which numbers best complete the pattern below.

52	45	38	31	24	?	?

A. 17 , 10
B. 17 , 24
C. 10 , 3
D. 18 , 8

4) Determine which numbers best complete the pattern below.

73	63	53	43	33	?	?

A. 23 , 13
B. 22 , 15
C. 13 , 3
D. 23 , 33

5) Determine which numbers best complete the pattern below.

76	69	62	55	48	?	?

A. 41 , 34
B. 34 , 27
C. 41 , 48
D. 39 , 32

6) Determine which numbers best complete the pattern below.

40	37	34	31	28	?	?

A. 22 , 19
B. 26 , 24
C. 25 , 22
D. 25 , 28

7) Determine which numbers best complete the pattern below.

50	44	38	32	26	?	?

A. 18 , 15
B. 20 , 26
C. 20 , 14
D. 14 , 8

8) Determine which numbers best complete the pattern below.

39	49	59	69	79	?	?

A. 69 , 59
B. 89 , 99
C. 99 , 109
D. 91 , 100

9) Determine which numbers best complete the pattern below.

20	29	38	47	56	?	?

A. 74 , 83
B. 47 , 38
C. 67 , 72
D. 65 , 74

10) Determine which numbers best complete the pattern below.

72	68	64	60	56	?	?

A. 50 , 47
B. 52 , 56
C. 48 , 44
D. 52 , 48

Answers

1. _____
2. _____
3. _____
4. _____
5. _____
6. _____
7. _____
8. _____
9. _____
10. _____

1-10	90	80	70	60	50	40	30	20	10	0

Determine which choice best continues the pattern.

1) Determine which numbers best complete the pattern below.

48	52	56	60	64	?	?

A. 60 , 56
B. 72 , 76
C. 68 , 72
D. 67 , 74

2) Determine which numbers best complete the pattern below.

64	58	52	46	40	?	?

A. 34 , 40
B. 36 , 26
C. 28 , 22
D. 34 , 28

3) Determine which numbers best complete the pattern below.

52	45	38	31	24	?	?

A. 17 , 10
B. 17 , 24
C. 10 , 3
D. 18 , 8

4) Determine which numbers best complete the pattern below.

73	63	53	43	33	?	?

A. 23 , 13
B. 22 , 15
C. 13 , 3
D. 23 , 33

5) Determine which numbers best complete the pattern below.

76	69	62	55	48	?	?

A. 41 , 34
B. 34 , 27
C. 41 , 48
D. 39 , 32

6) Determine which numbers best complete the pattern below.

40	37	34	31	28	?	?

A. 22 , 19
B. 26 , 24
C. 25 , 22
D. 25 , 28

7) Determine which numbers best complete the pattern below.

50	44	38	32	26	?	?

A. 18 , 15
B. 20 , 26
C. 20 , 14
D. 14 , 8

8) Determine which numbers best complete the pattern below.

39	49	59	69	79	?	?

A. 69 , 59
B. 89 , 99
C. 99 , 109
D. 91 , 100

9) Determine which numbers best complete the pattern below.

20	29	38	47	56	?	?

A. 74 , 83
B. 47 , 38
C. 67 , 72
D. 65 , 74

10) Determine which numbers best complete the pattern below.

72	68	64	60	56	?	?

A. 50 , 47
B. 52 , 56
C. 48 , 44
D. 52 , 48

Answers

1. C
2. D
3. A
4. A
5. A
6. C
7. C
8. B
9. D
10. D

1-10	90	80	70	60	50	40	30	20	10	0

Determine which choice best continues the pattern.

1) Determine which numbers best complete the pattern below.

19	23	27	31	35	?	?

A. 39 , 43
B. 37 , 41
C. 31 , 27
D. 43 , 47

2) Determine which numbers best complete the pattern below.

32	35	38	41	44	?	?

A. 47 , 50
B. 41 , 38
C. 50 , 53
D. 46 , 48

3) Determine which numbers best complete the pattern below.

61	56	51	46	41	?	?

A. 31 , 26
B. 36 , 41
C. 36 , 31
D. 34 , 30

4) Determine which numbers best complete the pattern below.

19	25	31	37	43	?	?

A. 37 , 31
B. 55 , 61
C. 48 , 53
D. 49 , 55

5) Determine which numbers best complete the pattern below.

91	83	75	67	59	?	?

A. 43 , 35
B. 51 , 59
C. 51 , 43
D. 49 , 41

6) Determine which numbers best complete the pattern below.

47	50	53	56	59	?	?

A. 62 , 65
B. 65 , 68
C. 56 , 53
D. 64 , 66

7) Determine which numbers best complete the pattern below.

1	10	19	28	37	?	?

A. 28 , 19
B. 55 , 64
C. 46 , 55
D. 48 , 53

8) Determine which numbers best complete the pattern below.

36	40	44	48	52	?	?

A. 56 , 60
B. 48 , 44
C. 55 , 62
D. 60 , 64

9) Determine which numbers best complete the pattern below.

48	42	36	30	24	?	?

A. 18 , 24
B. 16 , 11
C. 18 , 12
D. 12 , 6

10) Determine which numbers best complete the pattern below.

84	76	68	60	52	?	?

A. 44 , 36
B. 36 , 28
C. 46 , 34
D. 44 , 52

Answers

1. _____
2. _____
3. _____
4. _____
5. _____
6. _____
7. _____
8. _____
9. _____
10. _____

1-10	90	80	70	60	50	40	30	20	10	0

Determine which choice best continues the pattern.

1) Determine which numbers best complete the pattern below.

19	23	27	31	35	?	?

A. 39 , 43
B. 37 , 41
C. 31 , 27
D. 43 , 47

2) Determine which numbers best complete the pattern below.

32	35	38	41	44	?	?

A. 47 , 50
B. 41 , 38
C. 50 , 53
D. 46 , 48

3) Determine which numbers best complete the pattern below.

61	56	51	46	41	?	?

A. 31 , 26
B. 36 , 41
C. 36 , 31
D. 34 , 30

4) Determine which numbers best complete the pattern below.

19	25	31	37	43	?	?

A. 37 , 31
B. 55 , 61
C. 48 , 53
D. 49 , 55

5) Determine which numbers best complete the pattern below.

91	83	75	67	59	?	?

A. 43 , 35
B. 51 , 59
C. 51 , 43
D. 49 , 41

6) Determine which numbers best complete the pattern below.

47	50	53	56	59	?	?

A. 62 , 65
B. 65 , 68
C. 56 , 53
D. 64 , 66

7) Determine which numbers best complete the pattern below.

1	10	19	28	37	?	?

A. 28 , 19
B. 55 , 64
C. 46 , 55
D. 48 , 53

8) Determine which numbers best complete the pattern below.

36	40	44	48	52	?	?

A. 56 , 60
B. 48 , 44
C. 55 , 62
D. 60 , 64

9) Determine which numbers best complete the pattern below.

48	42	36	30	24	?	?

A. 18 , 24
B. 16 , 11
C. 18 , 12
D. 12 , 6

10) Determine which numbers best complete the pattern below.

84	76	68	60	52	?	?

A. 44 , 36
B. 36 , 28
C. 46 , 34
D. 44 , 52

Answers

1. A
2. A
3. C
4. D
5. C
6. A
7. C
8. A
9. C
10. A

1-10	90	80	70	60	50	40	30	20	10	0

Determine which choice best continues the pattern.

1) Determine which numbers best complete the pattern below.

68	63	58	53	48	?	?

A. 44 , 36
B. 43 , 38
C. 43 , 48
D. 38 , 33

2) Determine which numbers best complete the pattern below.

45	54	63	72	81	?	?

A. 92 , 98
B. 99 , 108
C. 90 , 99
D. 72 , 63

3) Determine which numbers best complete the pattern below.

29	34	39	44	49	?	?

A. 59 , 64
B. 44 , 39
C. 55 , 61
D. 54 , 59

4) Determine which numbers best complete the pattern below.

2	9	16	23	30	?	?

A. 38 , 42
B. 23 , 16
C. 37 , 44
D. 44 , 51

5) Determine which numbers best complete the pattern below.

61	58	55	52	49	?	?

A. 46 , 43
B. 47 , 45
C. 46 , 49
D. 43 , 40

6) Determine which numbers best complete the pattern below.

97	88	79	70	61	?	?

A. 52 , 61
B. 52 , 43
C. 53 , 44
D. 43 , 34

7) Determine which numbers best complete the pattern below.

50	57	64	71	78	?	?

A. 92 , 99
B. 71 , 64
C. 85 , 92
D. 86 , 90

8) Determine which numbers best complete the pattern below.

99	90	81	72	63	?	?

A. 56 , 47
B. 54 , 45
C. 45 , 36
D. 54 , 63

9) Determine which numbers best complete the pattern below.

2	10	18	26	34	?	?

A. 26 , 18
B. 42 , 50
C. 41 , 51
D. 50 , 58

10) Determine which numbers best complete the pattern below.

15	24	33	42	51	?	?

A. 61 , 67
B. 69 , 78
C. 60 , 69
D. 42 , 33

Answers

1. _____
2. _____
3. _____
4. _____
5. _____
6. _____
7. _____
8. _____
9. _____
10. _____

1-10	90	80	70	60	50	40	30	20	10	0

Determine which choice best continues the pattern.

1) Determine which numbers best complete the pattern below.

68	63	58	53	48	?	?

A. 44 , 36
B. 43 , 38
C. 43 , 48
D. 38 , 33

2) Determine which numbers best complete the pattern below.

45	54	63	72	81	?	?

A. 92 , 98
B. 99 , 108
C. 90 , 99
D. 72 , 63

3) Determine which numbers best complete the pattern below.

29	34	39	44	49	?	?

A. 59 , 64
B. 44 , 39
C. 55 , 61
D. 54 , 59

4) Determine which numbers best complete the pattern below.

2	9	16	23	30	?	?

A. 38 , 42
B. 23 , 16
C. 37 , 44
D. 44 , 51

5) Determine which numbers best complete the pattern below.

61	58	55	52	49	?	?

A. 46 , 43
B. 47 , 45
C. 46 , 49
D. 43 , 40

6) Determine which numbers best complete the pattern below.

97	88	79	70	61	?	?

A. 52 , 61
B. 52 , 43
C. 53 , 44
D. 43 , 34

7) Determine which numbers best complete the pattern below.

50	57	64	71	78	?	?

A. 92 , 99
B. 71 , 64
C. 85 , 92
D. 86 , 90

8) Determine which numbers best complete the pattern below.

99	90	81	72	63	?	?

A. 56 , 47
B. 54 , 45
C. 45 , 36
D. 54 , 63

9) Determine which numbers best complete the pattern below.

2	10	18	26	34	?	?

A. 26 , 18
B. 42 , 50
C. 41 , 51
D. 50 , 58

10) Determine which numbers best complete the pattern below.

15	24	33	42	51	?	?

A. 61 , 67
B. 69 , 78
C. 60 , 69
D. 42 , 33

Answers

1. B
2. C
3. D
4. C
5. A
6. B
7. C
8. B
9. B
10. C

1-10	90	80	70	60	50	40	30	20	10	0

Determine which choice best continues the pattern.

1) Determine which numbers best complete the pattern below.

56	53	50	47	44	?	?

A. 38 , 35
B. 41 , 44
C. 43 , 36
D. 41 , 38

2) Determine which numbers best complete the pattern below.

78	69	60	51	42	?	?

A. 24 , 15
B. 32 , 25
C. 33 , 42
D. 33 , 24

3) Determine which numbers best complete the pattern below.

18	24	30	36	42	?	?

A. 50 , 55
B. 54 , 60
C. 48 , 54
D. 36 , 30

4) Determine which numbers best complete the pattern below.

25	32	39	46	53	?	?

A. 46 , 39
B. 67 , 74
C. 60 , 67
D. 61 , 65

5) Determine which numbers best complete the pattern below.

43	46	49	52	55	?	?

A. 52 , 49
B. 56 , 63
C. 61 , 64
D. 58 , 61

6) Determine which numbers best complete the pattern below.

65	60	55	50	45	?	?

A. 35 , 30
B. 38 , 33
C. 40 , 35
D. 40 , 45

7) Determine which numbers best complete the pattern below.

70	63	56	49	42	?	?

A. 28 , 21
B. 35 , 28
C. 35 , 42
D. 37 , 30

8) Determine which numbers best complete the pattern below.

40	37	34	31	28	?	?

A. 22 , 19
B. 26 , 23
C. 25 , 22
D. 25 , 28

9) Determine which numbers best complete the pattern below.

4	10	16	22	28	?	?

A. 22 , 16
B. 40 , 46
C. 34 , 40
D. 36 , 39

10) Determine which numbers best complete the pattern below.

97	88	79	70	61	?	?

A. 52 , 61
B. 43 , 34
C. 52 , 43
D. 54 , 44

Answers

1. _____
2. _____
3. _____
4. _____
5. _____
6. _____
7. _____
8. _____
9. _____
10. _____

1-10	90	80	70	60	50	40	30	20	10	0

Determine which choice best continues the pattern.

1) Determine which numbers best complete the pattern below.

56	53	50	47	44	?	?

A. 38 , 35
B. 41 , 44
C. 43 , 36
D. 41 , 38

2) Determine which numbers best complete the pattern below.

78	69	60	51	42	?	?

A. 24 , 15
B. 32 , 25
C. 33 , 42
D. 33 , 24

3) Determine which numbers best complete the pattern below.

18	24	30	36	42	?	?

A. 50 , 55
B. 54 , 60
C. 48 , 54
D. 36 , 30

4) Determine which numbers best complete the pattern below.

25	32	39	46	53	?	?

A. 46 , 39
B. 67 , 74
C. 60 , 67
D. 61 , 65

5) Determine which numbers best complete the pattern below.

43	46	49	52	55	?	?

A. 52 , 49
B. 56 , 63
C. 61 , 64
D. 58 , 61

6) Determine which numbers best complete the pattern below.

65	60	55	50	45	?	?

A. 35 , 30
B. 38 , 33
C. 40 , 35
D. 40 , 45

7) Determine which numbers best complete the pattern below.

70	63	56	49	42	?	?

A. 28 , 21
B. 35 , 28
C. 35 , 42
D. 37 , 30

8) Determine which numbers best complete the pattern below.

40	37	34	31	28	?	?

A. 22 , 19
B. 26 , 23
C. 25 , 22
D. 25 , 28

9) Determine which numbers best complete the pattern below.

4	10	16	22	28	?	?

A. 22 , 16
B. 40 , 46
C. 34 , 40
D. 36 , 39

10) Determine which numbers best complete the pattern below.

97	88	79	70	61	?	?

A. 52 , 61
B. 43 , 34
C. 52 , 43
D. 54 , 44

Answers

1. D
2. D
3. C
4. C
5. D
6. C
7. B
8. C
9. C
10. C

1-10	90	80	70	60	50	40	30	20	10	0

Determine which choice best continues the pattern.

1) Determine which numbers best complete the pattern below.

35	38	41	44	47	?	?

A. 50 , 53
B. 44 , 41
C. 53 , 56
D. 49 , 54

2) Determine which numbers best complete the pattern below.

58	52	46	40	34	?	?

A. 27 , 23
B. 28 , 34
C. 22 , 16
D. 28 , 22

3) Determine which numbers best complete the pattern below.

100	92	84	76	68	?	?

A. 61 , 50
B. 60 , 68
C. 60 , 52
D. 52 , 44

4) Determine which numbers best complete the pattern below.

69	64	59	54	49	?	?

A. 39 , 34
B. 42 , 37
C. 44 , 49
D. 44 , 39

5) Determine which numbers best complete the pattern below.

20	24	28	32	36	?	?

A. 39 , 45
B. 32 , 28
C. 40 , 44
D. 44 , 48

6) Determine which numbers best complete the pattern below.

4	13	22	31	40	?	?

A. 31 , 22
B. 58 , 67
C. 47 , 56
D. 49 , 58

7) Determine which numbers best complete the pattern below.

107	98	89	80	71	?	?

A. 61 , 55
B. 62 , 71
C. 62 , 53
D. 53 , 44

8) Determine which numbers best complete the pattern below.

90	80	70	60	50	?	?

A. 39 , 28
B. 40 , 30
C. 30 , 20
D. 40 , 50

9) Determine which numbers best complete the pattern below.

27	30	33	36	39	?	?

A. 36 , 33
B. 45 , 48
C. 40 , 47
D. 42 , 45

10) Determine which numbers best complete the pattern below.

41	49	57	65	73	?	?

A. 89 , 97
B. 81 , 89
C. 65 , 57
D. 80 , 87

Answers

1. _____
2. _____
3. _____
4. _____
5. _____
6. _____
7. _____
8. _____
9. _____
10. _____

1-10	90	80	70	60	50	40	30	20	10	0

Determine which choice best continues the pattern.

1) Determine which numbers best complete the pattern below.

35	38	41	44	47	?	?

A. 50 , 53
B. 44 , 41
C. 53 , 56
D. 49 , 54

2) Determine which numbers best complete the pattern below.

58	52	46	40	34	?	?

A. 27 , 23
B. 28 , 34
C. 22 , 16
D. 28 , 22

3) Determine which numbers best complete the pattern below.

100	92	84	76	68	?	?

A. 61 , 50
B. 60 , 68
C. 60 , 52
D. 52 , 44

4) Determine which numbers best complete the pattern below.

69	64	59	54	49	?	?

A. 39 , 34
B. 42 , 37
C. 44 , 49
D. 44 , 39

5) Determine which numbers best complete the pattern below.

20	24	28	32	36	?	?

A. 39 , 45
B. 32 , 28
C. 40 , 44
D. 44 , 48

6) Determine which numbers best complete the pattern below.

4	13	22	31	40	?	?

A. 31 , 22
B. 58 , 67
C. 47 , 56
D. 49 , 58

7) Determine which numbers best complete the pattern below.

107	98	89	80	71	?	?

A. 61 , 55
B. 62 , 71
C. 62 , 53
D. 53 , 44

8) Determine which numbers best complete the pattern below.

90	80	70	60	50	?	?

A. 39 , 28
B. 40 , 30
C. 30 , 20
D. 40 , 50

9) Determine which numbers best complete the pattern below.

27	30	33	36	39	?	?

A. 36 , 33
B. 45 , 48
C. 40 , 47
D. 42 , 45

10) Determine which numbers best complete the pattern below.

41	49	57	65	73	?	?

A. 89 , 97
B. 81 , 89
C. 65 , 57
D. 80 , 87

Answers

1. A
2. D
3. C
4. D
5. C
6. D
7. C
8. B
9. D
10. B

1-10	90	80	70	60	50	40	30	20	10	0

Determine which choice best continues the pattern.

1) Determine which numbers best complete the pattern below.

6	10	14	18	22	?	?

A. 18 , 14
B. 26 , 30
C. 30 , 34
D. 24 , 29

2) Determine which numbers best complete the pattern below.

72	68	64	60	56	?	?

A. 53 , 49
B. 52 , 48
C. 52 , 56
D. 48 , 44

3) Determine which numbers best complete the pattern below.

16	14	12	10	8	?	?

A. 4 , 5
B. 4 , 2
C. 6 , 4
D. 6 , 8

4) Determine which numbers best complete the pattern below.

35	42	49	56	63	?	?

A. 56 , 49
B. 68 , 78
C. 70 , 77
D. 77 , 84

5) Determine which numbers best complete the pattern below.

42	40	38	36	34	?	?

A. 30 , 28
B. 32 , 30
C. 32 , 34
D. 31 , 31

6) Determine which numbers best complete the pattern below.

11	17	23	29	35	?	?

A. 29 , 23
B. 41 , 47
C. 47 , 53
D. 40 , 45

7) Determine which numbers best complete the pattern below.

43	48	53	58	63	?	?

A. 68 , 73
B. 73 , 78
C. 69 , 71
D. 58 , 53

8) Determine which numbers best complete the pattern below.

7	9	11	13	15	?	?

A. 13 , 11
B. 19 , 17
C. 19 , 21
D. 17 , 19

9) Determine which numbers best complete the pattern below.

44	48	52	56	60	?	?

A. 56 , 52
B. 68 , 72
C. 62 , 66
D. 64 , 68

10) Determine which numbers best complete the pattern below.

88	80	72	64	56	?	?

A. 40 , 32
B. 49 , 39
C. 48 , 40
D. 48 , 56

Answers

1. _____
2. _____
3. _____
4. _____
5. _____
6. _____
7. _____
8. _____
9. _____
10. _____

1-10	90	80	70	60	50	40	30	20	10	0

Determine which choice best continues the pattern.

1) Determine which numbers best complete the pattern below.

6	10	14	18	22	?	?

A. 18 , 14
B. 26 , 30
C. 30 , 34
D. 24 , 29

2) Determine which numbers best complete the pattern below.

72	68	64	60	56	?	?

A. 53 , 49
B. 52 , 48
C. 52 , 56
D. 48 , 44

3) Determine which numbers best complete the pattern below.

16	14	12	10	8	?	?

A. 4 , 5
B. 4 , 2
C. 6 , 4
D. 6 , 8

4) Determine which numbers best complete the pattern below.

35	42	49	56	63	?	?

A. 56 , 49
B. 68 , 78
C. 70 , 77
D. 77 , 84

5) Determine which numbers best complete the pattern below.

42	40	38	36	34	?	?

A. 30 , 28
B. 32 , 30
C. 32 , 34
D. 31 , 31

6) Determine which numbers best complete the pattern below.

11	17	23	29	35	?	?

A. 29 , 23
B. 41 , 47
C. 47 , 53
D. 40 , 45

7) Determine which numbers best complete the pattern below.

43	48	53	58	63	?	?

A. 68 , 73
B. 73 , 78
C. 69 , 71
D. 58 , 53

8) Determine which numbers best complete the pattern below.

7	9	11	13	15	?	?

A. 13 , 11
B. 19 , 17
C. 19 , 21
D. 17 , 19

9) Determine which numbers best complete the pattern below.

44	48	52	56	60	?	?

A. 56 , 52
B. 68 , 72
C. 62 , 66
D. 64 , 68

10) Determine which numbers best complete the pattern below.

88	80	72	64	56	?	?

A. 40 , 32
B. 49 , 39
C. 48 , 40
D. 48 , 56

Answers

1. B
2. B
3. C
4. C
5. B
6. B
7. A
8. D
9. D
10. C

1-10	90	80	70	60	50	40	30	20	10	0

Determine which choice best continues the pattern.

1) Determine which numbers best complete the pattern below.

64	60	56	52	48	?	?

A. 44 , 48
B. 44 , 40
C. 46 , 39
D. 40 , 36

2) Determine which numbers best complete the pattern below.

6	8	10	12	14	?	?

A. 18 , 20
B. 15 , 17
C. 16 , 18
D. 12 , 10

3) Determine which numbers best complete the pattern below.

65	58	51	44	37	?	?

A. 23 , 16
B. 32 , 25
C. 30 , 37
D. 30 , 23

4) Determine which numbers best complete the pattern below.

70	64	58	52	46	?	?

A. 40 , 46
B. 38 , 35
C. 40 , 34
D. 34 , 28

5) Determine which numbers best complete the pattern below.

85	80	75	70	65	?	?

A. 60 , 65
B. 61 , 53
C. 55 , 50
D. 60 , 55

6) Determine which numbers best complete the pattern below.

71	68	65	62	59	?	?

A. 53 , 50
B. 56 , 59
C. 58 , 55
D. 56 , 53

7) Determine which numbers best complete the pattern below.

14	22	30	38	46	?	?

A. 38 , 30
B. 54 , 62
C. 62 , 70
D. 55 , 64

8) Determine which numbers best complete the pattern below.

14	23	32	41	50	?	?

A. 59 , 68
B. 58 , 67
C. 41 , 32
D. 68 , 77

9) Determine which numbers best complete the pattern below.

81	71	61	51	41	?	?

A. 21 , 11
B. 31 , 41
C. 31 , 21
D. 33 , 22

10) Determine which numbers best complete the pattern below.

100	91	82	73	64	?	?

A. 55 , 46
B. 46 , 37
C. 55 , 64
D. 56 , 44

Answers

1. _____
2. _____
3. _____
4. _____
5. _____
6. _____
7. _____
8. _____
9. _____
10. _____

1-10	90	80	70	60	50	40	30	20	10	0

Continuing Patterns Name: **Answer Key**

Determine which choice best continues the pattern.

1) Determine which numbers best complete the pattern below.

64	60	56	52	48	?	?

A. 44 , 48
B. 44 , 40
C. 46 , 39
D. 40 , 36

2) Determine which numbers best complete the pattern below.

6	8	10	12	14	?	?

A. 18 , 20
B. 15 , 17
C. 16 , 18
D. 12 , 10

3) Determine which numbers best complete the pattern below.

65	58	51	44	37	?	?

A. 23 , 16
B. 32 , 25
C. 30 , 37
D. 30 , 23

4) Determine which numbers best complete the pattern below.

70	64	58	52	46	?	?

A. 40 , 46
B. 38 , 35
C. 40 , 34
D. 34 , 28

5) Determine which numbers best complete the pattern below.

85	80	75	70	65	?	?

A. 60 , 65
B. 61 , 53
C. 55 , 50
D. 60 , 55

6) Determine which numbers best complete the pattern below.

71	68	65	62	59	?	?

A. 53 , 50
B. 56 , 59
C. 58 , 55
D. 56 , 53

7) Determine which numbers best complete the pattern below.

14	22	30	38	46	?	?

A. 38 , 30
B. 54 , 62
C. 62 , 70
D. 55 , 64

8) Determine which numbers best complete the pattern below.

14	23	32	41	50	?	?

A. 59 , 68
B. 58 , 67
C. 41 , 32
D. 68 , 77

9) Determine which numbers best complete the pattern below.

81	71	61	51	41	?	?

A. 21 , 11
B. 31 , 41
C. 31 , 21
D. 33 , 22

10) Determine which numbers best complete the pattern below.

100	91	82	73	64	?	?

A. 55 , 46
B. 46 , 37
C. 55 , 64
D. 56 , 44

Answers

1. B
2. C
3. D
4. C
5. D
6. D
7. B
8. A
9. C
10. A

1-10	90	80	70	60	50	40	30	20	10	0