Find Positive and Negative Sums on a Numberline Name:

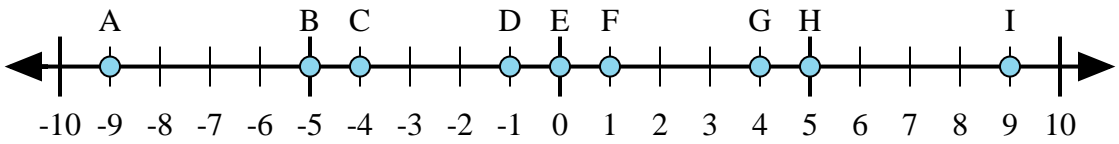

Determine which letter in the numberline best represents the answer to each problem.

1) (-5) + 4 =

2) (-4) + (-5) =

3) 4 + 5 =

4) (-4) + 5 =

5) 5 + (-4) =

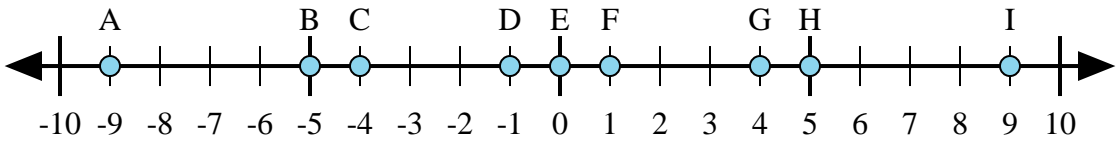

6) (-5) + (-4) =

7) 5 + (-4) =

8) 4 + (-5) =

9) (-5) + 4 =

10) 5 + 4 =

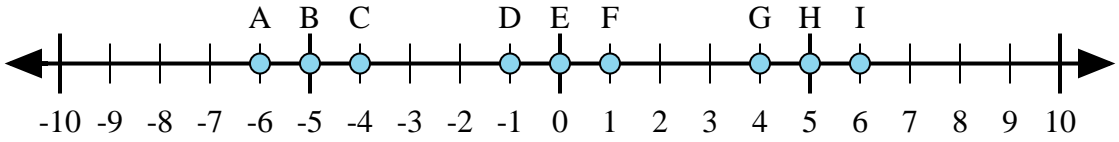

11) (-5) + (-1) =

12) (-5) + 1 =

13) 5 + 1 =

14) 1 + (-5) =

15) (-1) + 5 =

Answers

1. _____
2. _____
3. _____
4. _____
5. _____
6. _____
7. _____
8. _____
9. _____
10. _____
11. _____
12. _____
13. _____
14. _____
15. _____

1-10	93	87	80	73	67	60	53	47	40	33
11-15	27	20	13	7	0					

Find Positive and Negative Sums on a Numberline Name: **Answer Key**

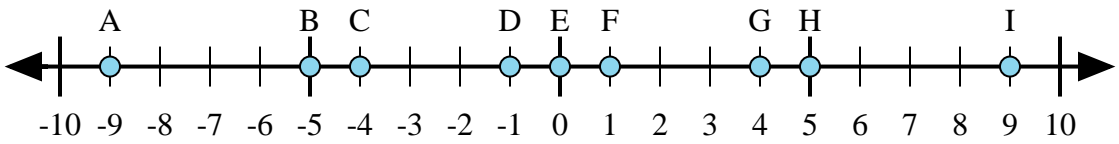

Determine which letter in the numberline best represents the answer to each problem.

1) (-5) + 4 =

2) (-4) + (-5) =

3) 4 + 5 =

4) (-4) + 5 =

5) 5 + (-4) =

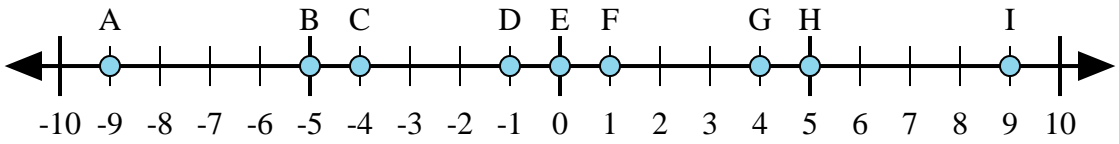

6) (-5) + (-4) =

7) 5 + (-4) =

8) 4 + (-5) =

9) (-5) + 4 =

10) 5 + 4 =

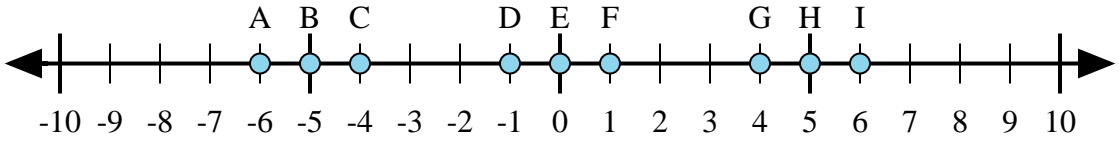

11) (-5) + (-1) =

12) (-5) + 1 =

13) 5 + 1 =

14) 1 + (-5) =

15) (-1) + 5 =

Answers

1. D
2. A
3. I
4. F
5. F
6. A
7. F
8. D
9. D
10. I
11. A
12. C
13. I
14. C
15. G

1-10	93	87	80	73	67	60	53	47	40	33
11-15	27	20	13	7	0					