Rewriting Multiplication Problems

Name:

Express each set as a multiplication problem.

Ex)

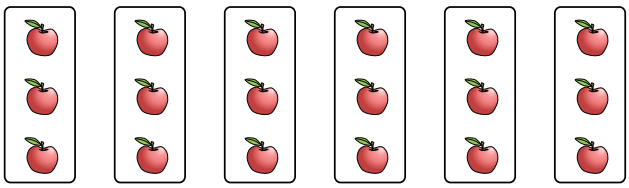

1)

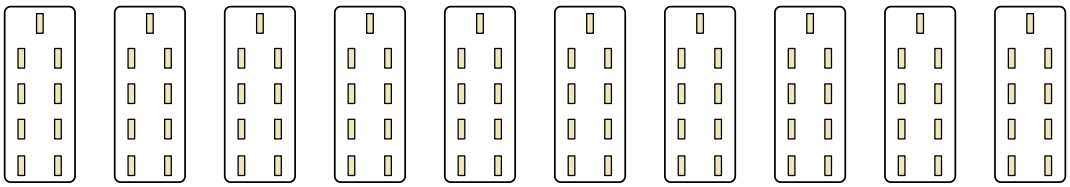

2)

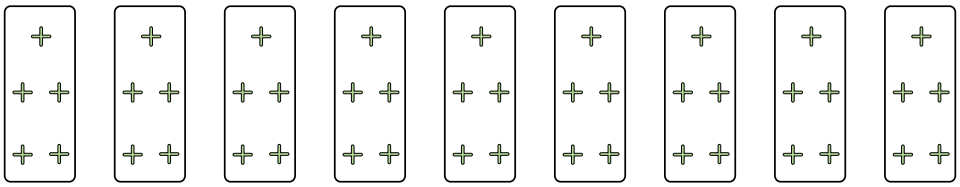

3)

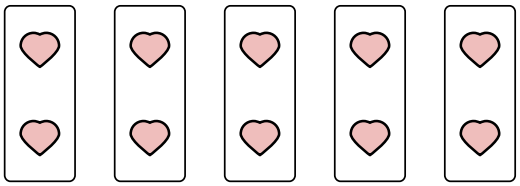

4)

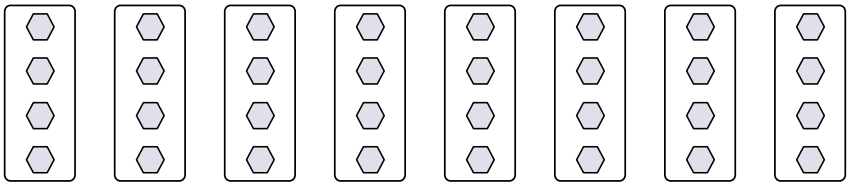

5)

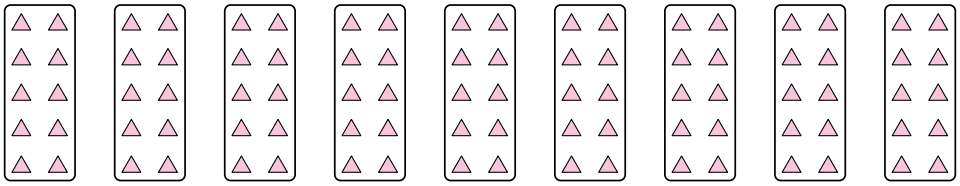

6)

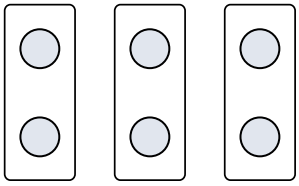

7)

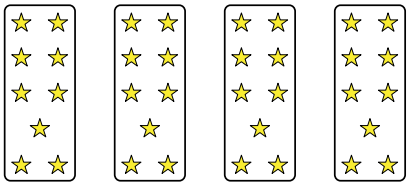

8)

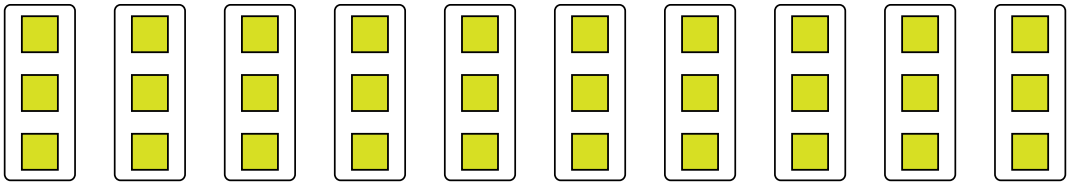

Answers

Ex. 6×3=18

1. _____

2. _____

3. _____

4. _____

5. _____

6. _____

7. _____

8. _____

1-8	88	75	63	50	38	25	13	0

Rewriting Multiplication Problems

Name: **Answer Key**

Express each set as a multiplication problem.

Ex)

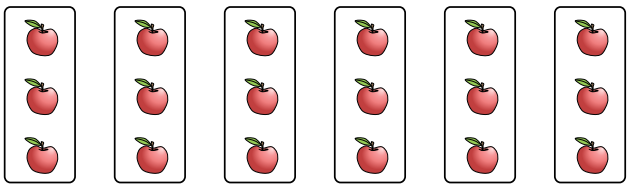

1)

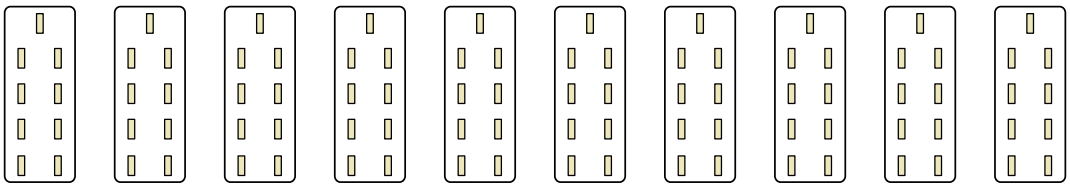

2)

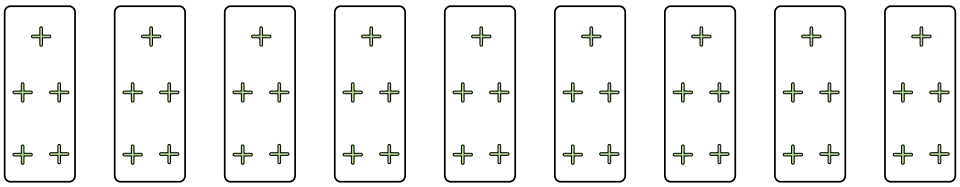

3)

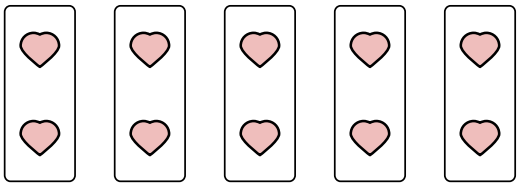

4)

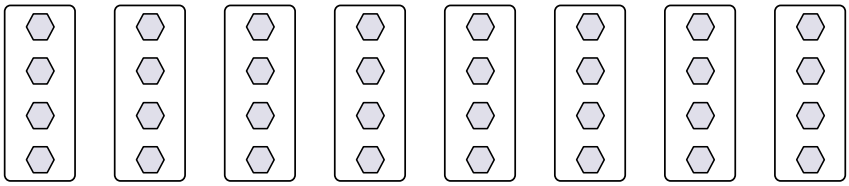

5)

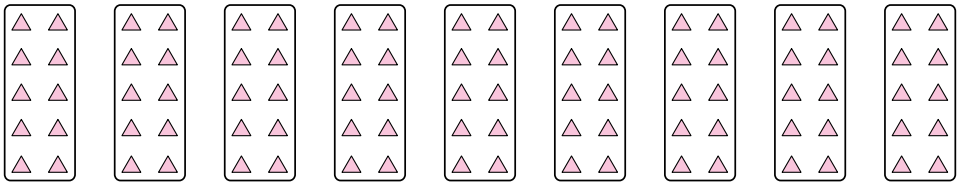

6)

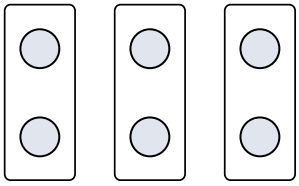

7)

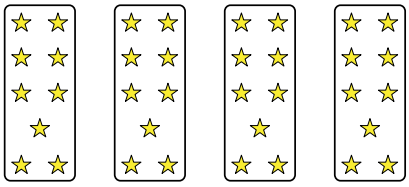

8)

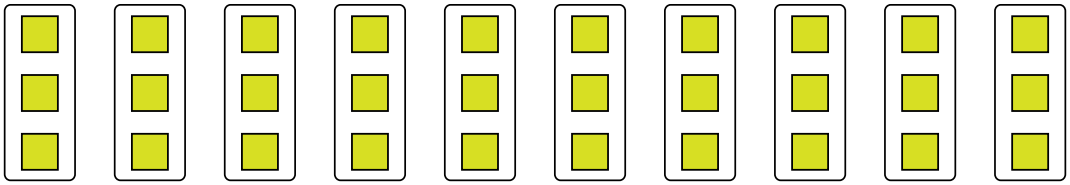

Answers

Ex. 6×3=18

1. 10×9=90

2. 9×5=45

3. 5×2=10

4. 8×4=32

5. 9×10=90

6. 3×2=6

7. 4×9=36

8. 10×3=30

1-8	88	75	63	50	38	25	13	0