Estimating Distance (American) Name:

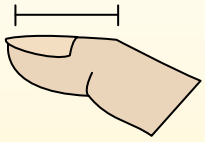

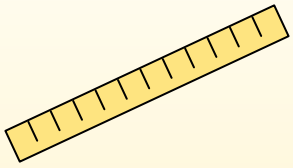

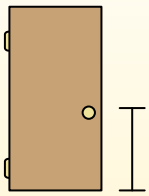

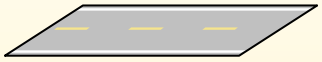

Determine which letter best represents the length / height.

Inch (in)	Foot (ft)	Yard (yd)	Mile (mi)
An inch is about the distance of the last joint of your finger.	A foot is 12 inches. The length of a ruler.	1 yard is the same as 3 feet. From the floor to a door knob is about 1 yard.	A mile is 5,280 feet. Most major roads are at least a mile long.

1)

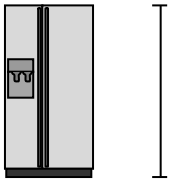

Refrigerator
A. 6 feet
B. 12 inches
C. 4 yards
D. 1 foot

2)

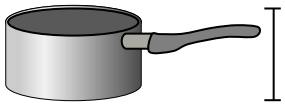

Cooking Pot
A. 1 inch
B. 2 feet
C. 4 inches
D. 10 inches

3)

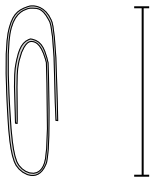

Paperclip
A. 2 feet
B. 1 foot
C. 4 inches
D. 1 inch

4)

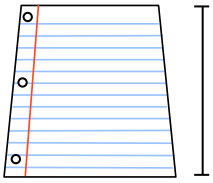

Notebook Paper
A. 2 feet
B. 6 inches
C. 1 yard
D. 11 inches

5)

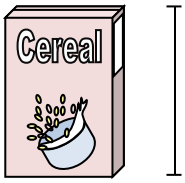

Cereal Box Height
A. 2 feet
B. 4 inches
C. 1 inch
D. 1 foot

6)

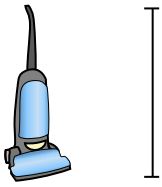

Vacuum
A. 3 yards
B. 11 inches
C. 4 feet
D. 1 foot

7)

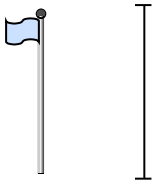

Flag Pole
A. 10 yards
B. 1 mile
C. 5 feet
D. 12 inches

8)

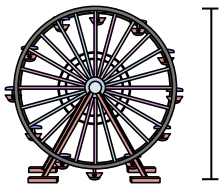

Ferris Wheel
A. 75 feet
B. 1 mile
C. 100 inches
D. 6 yards

9)

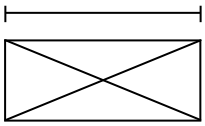

Envelope
A. 3 inches
B. 7 inches
C. 1 foot
D. 1 inch

Answers

1. _____
2. _____
3. _____
4. _____
5. _____
6. _____
7. _____
8. _____
9. _____

Estimating Distance (American) Name: **Answer Key**

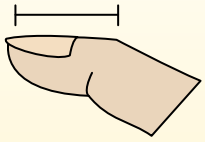

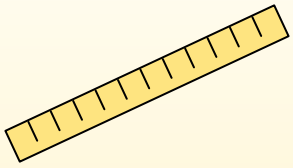

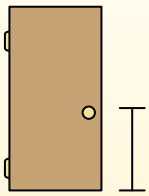

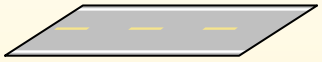

Determine which letter best represents the length / height.

Inch (in)	Foot (ft)	Yard (yd)	Mile (mi)
An inch is about the distance of the last joint of your finger.	A foot is 12 inches. The length of a ruler.	1 yard is the same as 3 feet. From the floor to a door knob is about 1 yard.	A mile is 5,280 feet. Most major roads are at least a mile long.

1)

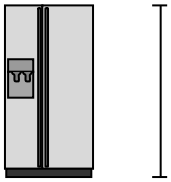

Refrigerator
A. 6 feet
B. 12 inches
C. 4 yards
D. 1 foot

2)

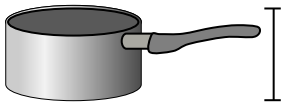

Cooking Pot
A. 1 inch
B. 2 feet
C. 4 inches
D. 10 inches

3)

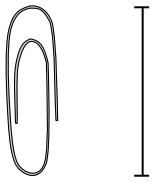

Paperclip
A. 2 feet
B. 1 foot
C. 4 inches
D. 1 inch

4)

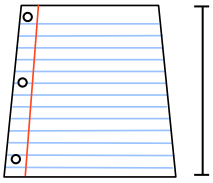

Notebook Paper
A. 2 feet
B. 6 inches
C. 1 yard
D. 11 inches

5)

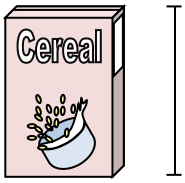

Cereal Box Height
A. 2 feet
B. 4 inches
C. 1 inch
D. 1 foot

6)

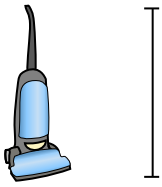

Vacuum
A. 3 yards
B. 11 inches
C. 4 feet
D. 1 foot

7)

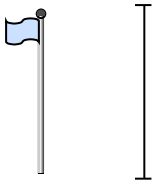

Flag Pole
A. 10 yards
B. 1 mile
C. 5 feet
D. 12 inches

8)

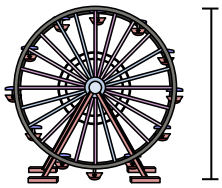

Ferris Wheel
A. 75 feet
B. 1 mile
C. 100 inches
D. 6 yards

9)

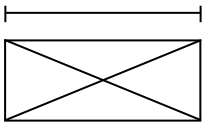

Envelope
A. 3 inches
B. 7 inches
C. 1 foot
D. 1 inch

Answers

1. A
2. D
3. D
4. D
5. D
6. C
7. A
8. A
9. B