Dividing with a Numberline

Name:

Use the numberline to solve each problem. The first is marked for you.

1)

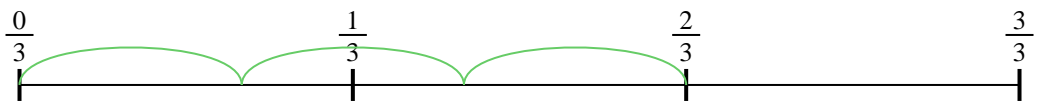

$\frac{2}{3} \div 3$

2)

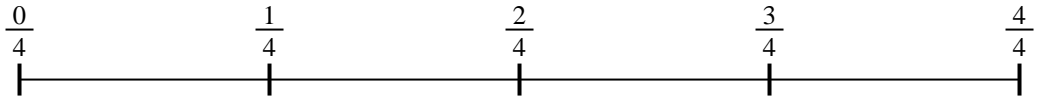

$\frac{3}{4} \div 2$

3)

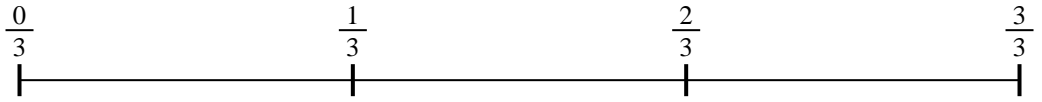

$\frac{2}{3} \div 5$

4)

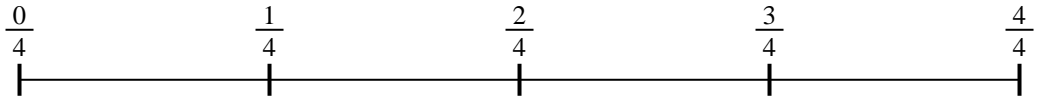

$\frac{3}{4} \div 6$

5)

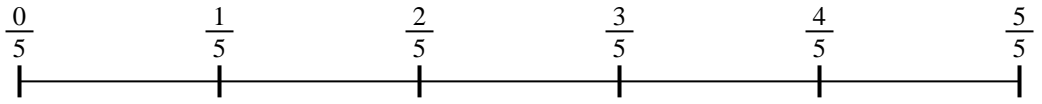

$\frac{4}{5} \div 3$

6)

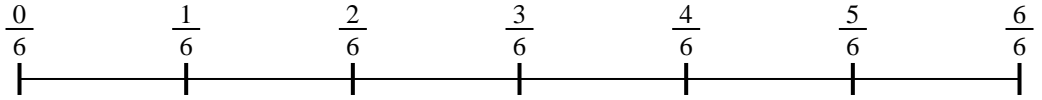

$\frac{4}{6} \div 2$

7)

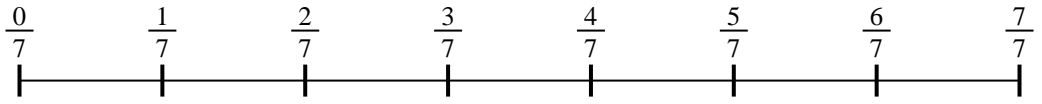

$\frac{3}{7} \div 4$

8)

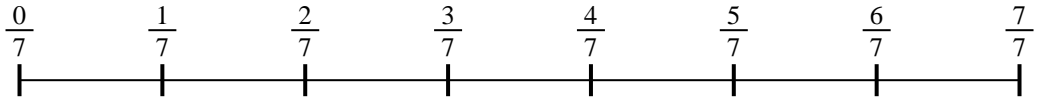

$\frac{6}{7} \div 3$

9)

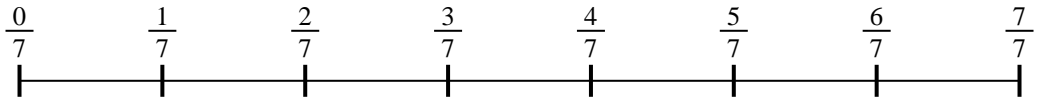

$\frac{3}{7} \div 5$

Answers

1. _____
2. _____
3. _____
4. _____
5. _____
6. _____
7. _____
8. _____
9. _____

1-9	89	78	67	56	44	33	22	11	0

Dividing with a Numberline

Name: **Answer Key**

Use the numberline to solve each problem. The first is marked for you.

1)

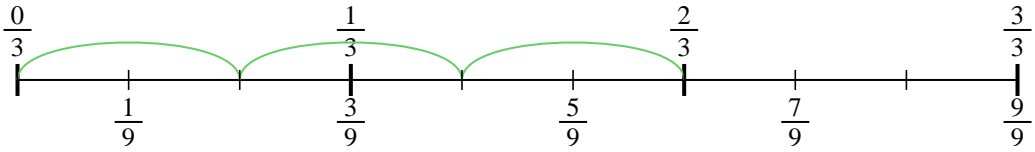

$\frac{2}{3} \div 3$

2)

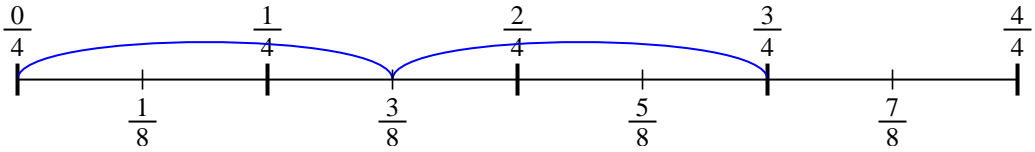

$\frac{3}{4} \div 2$

3)

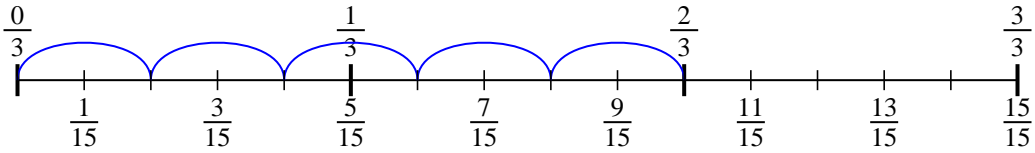

$\frac{2}{3} \div 5$

4)

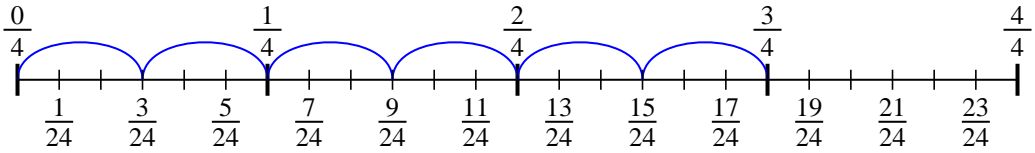

$\frac{3}{4} \div 6$

5)

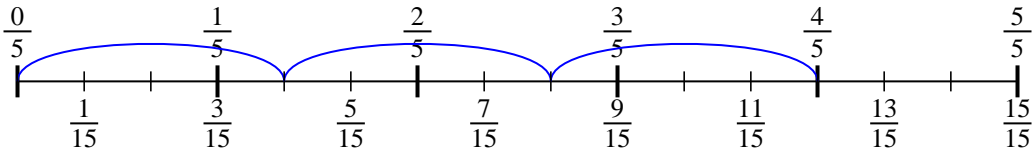

$\frac{4}{5} \div 3$

6)

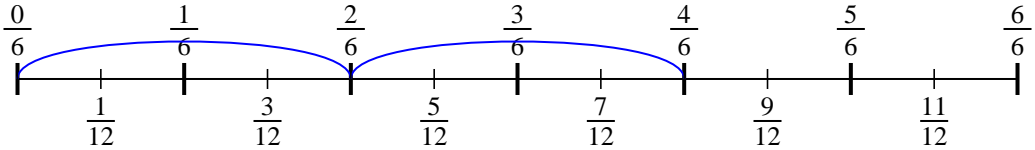

$\frac{4}{6} \div 2$

7)

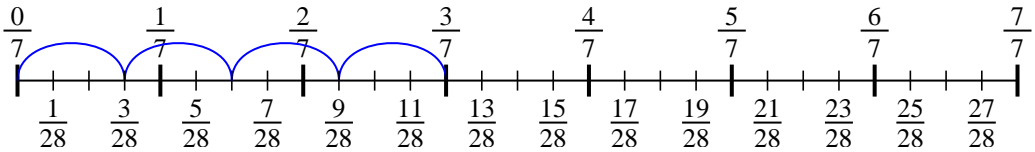

$\frac{3}{7} \div 4$

8)

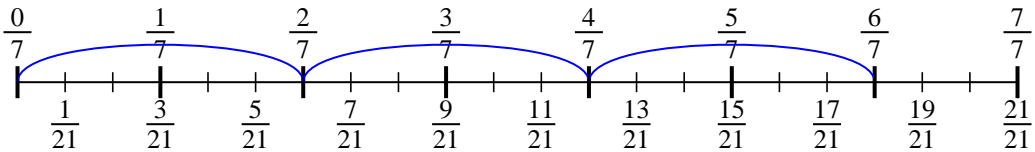

$\frac{6}{7} \div 3$

9)

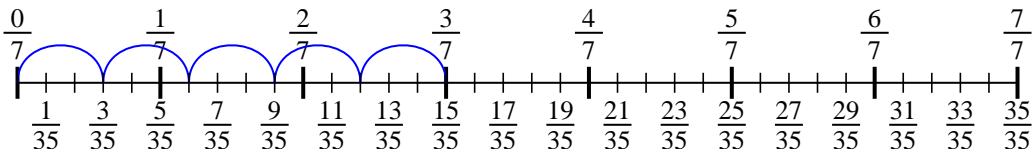

$\frac{3}{7} \div 5$

Answers

1. $\frac{2}{9}$
2. $\frac{3}{8}$
3. $\frac{2}{15}$
4. $\frac{3}{24}$
5. $\frac{4}{15}$
6. $\frac{4}{12}$
7. $\frac{3}{28}$
8. $\frac{6}{21}$
9. $\frac{3}{35}$

1-9	89	78	67	56	44	33	22	11	0

Dividing with a Numberline

Name:

Use the numberline to solve each problem. The first is marked for you.

$^{3}/_{24}$	$^{2}/_{15}$	$^{3}/_{28}$	$^{2}/_{9}$
$^{6}/_{21}$	$^{4}/_{12}$	$^{3}/_{8}$	$^{3}/_{35}$
$^{4}/_{15}$			

1)

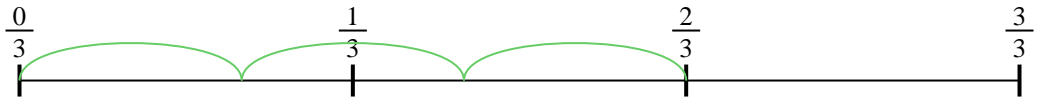

$^{2}/_{3} \div 3$

2)

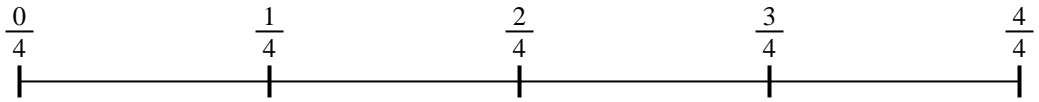

$^{3}/_{4} \div 2$

3)

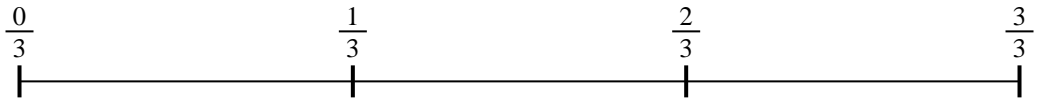

$^{2}/_{3} \div 5$

4)

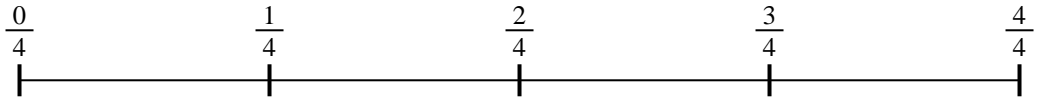

$^{3}/_{4} \div 6$

5)

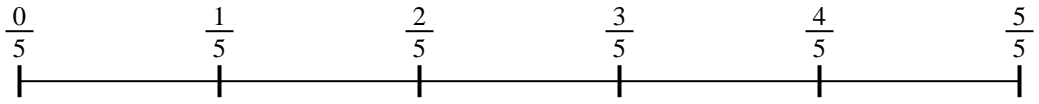

$^{4}/_{5} \div 3$

6)

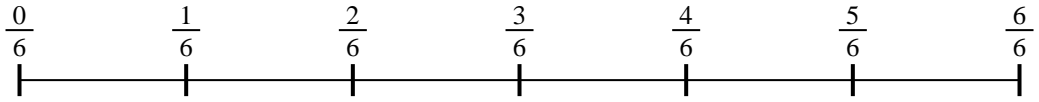

$^{4}/_{6} \div 2$

7)

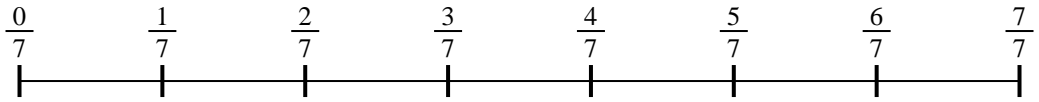

$^{3}/_{7} \div 4$

8)

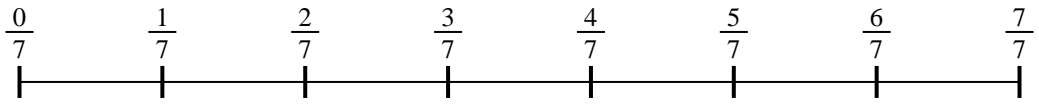

$^{6}/_{7} \div 3$

9)

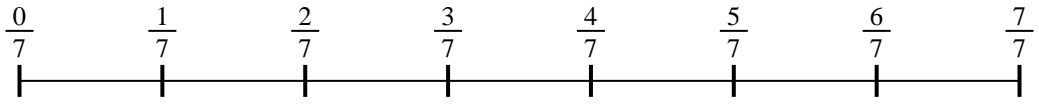

$^{3}/_{7} \div 5$

Answers

1. _____
2. _____
3. _____
4. _____
5. _____
6. _____
7. _____
8. _____
9. _____

1-9	89	78	67	56	44	33	22	11	0